Distribution of Marks

01. Paper I – $1 \times 50 = 50$

02. Paper II

Part A – 20 Marks for each Question - $20 \times 4 = 80$

Part B – 30 Marks for each Question - $30 \times 4 = 120$

200

Final Marks – Paper I $= 50$

Paper II – $\frac{200}{4} = 50$

Total Marks 100

සියලු ම හිමිකම් ඇවිරිණි / முழுப் பதிப்புரிமையுடையது / All Rights Reserved]

නව නිර්දේශය / புதிய பாடத்திட்டம் / New Syllabus

NEW

ශ්‍රී ලංකා විභාග දෙපාර්තමේන්තුව
இலங்கைப் பரீட்சைத் திணைக்களம்
Department of Examinations, Sri Lanka

අධ්‍යයන පොදු සහතික පත්‍ර (උසස් පෙළ) විභාගය, 2019 අගෝස්තු
கல்விப் பொதுத் தராதரப் பத்திர (உயர் தர)ப் பரீட்சை, 2019 ஓகஸ்ற்
General Certificate of Education (Adv. Level) Examination, August 2019

09.08.2019 / 0830 – 1030

භෞතික විද්‍යාව I
பௌதிகவியல் I
Physics I

01 E I

පැය දෙකයි
இரண்டு மணித்தியாலம்
Two hours

Instructions:

- ✻ *This question paper consists of* **50** *questions in* **12** *pages.*
- ✻ *Answer* ***all*** *the questions.*
- ✻ *Write your* ***Index Number*** *in the space provided in the answer sheet.*
- ✻ *Read the instructions given on the back of the answer sheet carefully.*
- ✻ *In each of the questions* **1** *to* **50**, *pick one of the alternatives from* (1), (2), (3), (4), (5) *which is* ***correct*** *or* ***most appropriate*** *and* ***mark your response on the answer sheet with a cross*** (×) ***in accordance with the instructions given on the back of the answer sheet.***

Use of calculators is not allowed.

(Consider that the acceleration due to gravity, $g = 10\,\mathrm{m\,s^{-2}}$)

1. Which of the following is **not** a fundamental unit?
(1) m (2) J (3) cd (4) K (5) mol

2. The dimensions of the gravitational constant G are given by
(1) $L^2M^{-1}T^{-1}$ (2) L^2M^{-2} (3) $L^2M^{-2}T^{-1}$ (4) $L^3M^{-1}T^{-2}$ (5) $L^3M^{-2}T^{-2}$

3. When a bipolar junction transistor operates in saturation mode, a further increase in base current will
(1) turn on the transistor. (2) turn off the transistor.
(3) increase the collector current. (4) decrease the collector current.
(5) not change the collector current.

4. According to the evidences found in Particle Physics, matter is composed of
(1) 6 quarks. (2) 6 leptons.
(3) 4 quarks and 4 leptons. (4) 6 quarks and 4 leptons.
(5) 6 quarks and 6 leptons.

5. The variation of the gravitational potential $V(r)$ due to a point mass, with distance r is best represented by

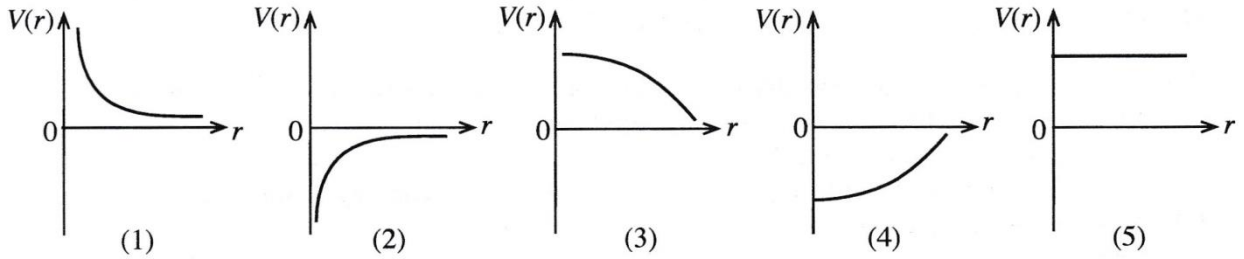

6. Which of the following statements is **incorrect** regarding thermometry?
(1) There must be a measurable physical quantity that varies with temperature.
(2) Mercury-glass thermometers consist of thin-walled glass bulbs.
(3) By using a mercury-glass thermometer with a large mercury bulb, the range of measurements can be increased.
(4) Two different types of thermometers may give slightly different readings at the same temperature as all thermometric properties are not equally sensitive.
(5) Having a large contact angle between mercury and glass is an advantage for accurate readings in mercury-glass thermometer.

7. Consider the following statements regarding the physical properties of ultraviolet and ultrasound waves.

(A) Energy of both waves depends on their frequencies.
(B) Both waves have the ability of ionizing materials.
(C) Both waves can be polarized.

Which of the above statements is/are **incorrect**?

(1) Only A (2) Only A and B (3) Only A and C
(4) Only B and C (5) All A, B, and C

8.

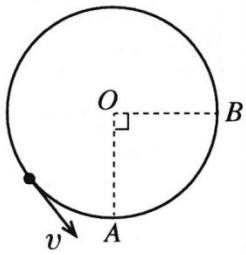

An object is moving in a circular path at a constant speed v as shown in the figure. The change in velocity of the object, when moving from A to B is

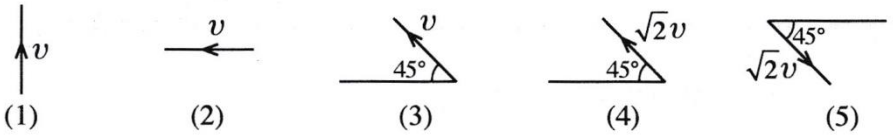

(1) (2) (3) (4) (5)

9. A weightlifter lifts a weight vertically up (positive direction) with his hands. The signs of the work done by

(a) his hands on the weight,
(b) gravity on the weight, and
(c) the weight on his hands, respectively, are

	(a)	(b)	(c)
(1)	+	+	+
(2)	+	–	+
(3)	+	–	–
(4)	–	+	–
(5)	–	–	+

10.

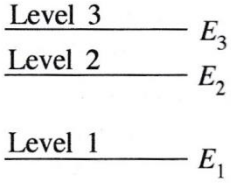

Consider the following statements regarding a three-level LASER system having energies E_1, E_2, and E_3 ($E_1 < E_2 < E_3$) as shown in the figure.

(A) The LASER action occurs between energy levels 2 and 1.
(B) The frequency of pumping radiation is $\frac{E_3 - E_2}{h}$.
(C) Level 3 is known as the metastable energy level.

Which of the above statements is/are correct?

(1) Only A (2) Only B (3) Only C
(4) Only A and C (5) Only B and C

11. Consider the following statements made regarding the velocity of sound in earth atmosphere.

(A) It does not change with altitude at constant temperature.
(B) It always increases with decreasing pressure.
(C) It decreases with increasing altitude as a result of decreasing temperature.

Which of the above statements is/are correct?

(1) Only A (2) Only B (3) Only C
(4) Only A and C (5) All A, B, and C

12. Which of the following statements regarding the X-ray production in common applications is **incorrect**?

(1) Two circuits are used in the X-ray production system.
(2) Anode could be damaged due to the bombardment of electrons.
(3) Low voltage is sufficient to heat the cathode.
(4) Energy of the X-rays emitted depends on the current through the filament.
(5) X-ray tube must be evacuated to avoid the energy loss of electrons.

13. Consider the following statements regarding the dew point of air having water vapour in a closed container.

(A) At dew point, unsaturated water vapour becomes saturated water vapour.
(B) If the temperature is reduced below the dew point, some of the vapour will condense.
(C) At dew point, if the volume of the container is reduced, the absolute humidity of the air will decrease.

Which of the above statements is/are correct?

(1) Only A (2) Only B (3) Only A and B
(4) Only A and C (5) All A, B, and C

14. When the tension of a wire is slowly increased from T_1 to T_2 within the proportional limit, its length changes from l_1 to l_2. The energy stored in the wire during this process is

(1) $(T_2 + T_1)(l_2 - l_1)$ (2) $\frac{1}{2}(T_2 - T_1)(l_2 + l_1)$
(3) $\frac{1}{2}(T_2 - T_1)(l_2 - l_1)$ (4) $\frac{1}{2}(T_2 + T_1)(l_2 + l_1)$
(5) $\frac{1}{2}(T_2 + T_1)(l_2 - l_1)$

15. Hydrogen gas in a container is maintained at standard temperature (300 K) and pressure (1×10^5 N m^{-2}). If the root mean square speed of hydrogen molecules is 2 km s^{-1}, what is the density of hydrogen in the container?

(1) 0·038 kg m^{-3} (2) 0·075 kg m^{-3} (3) 0·150 kg m^{-3} (4) 1·225 kg m^{-3} (5) 2·450 kg m^{-3}

16.

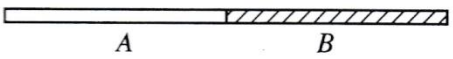

A composite rod is formed by connecting two rods A and B as shown in the figure. Longitudinal wave velocities in rods A and B are 3210 m s^{-1} and 6420 m s^{-1}, respectively. A longitudinal pulse applied at the free end of the rod A propagates with a wavelength of 2 m. What is the wavelength of this wave when it propagates through rod B?

(1) 1 m (2) 2 m (3) 3 m (4) 4 m (5) 5 m

17.

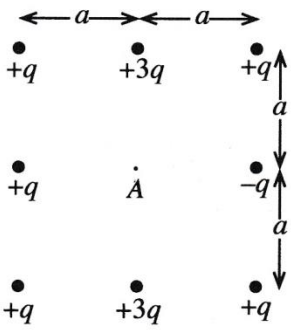

The magnitude and the direction of the electric field at point A due to the point charge distribution shown in the figure are

(1) $\frac{2q}{4\pi\varepsilon_0 a^2} \rightarrow$ (2) $\frac{q}{4\pi\varepsilon_0 a^2} \uparrow$
(3) $\frac{2q}{4\pi\varepsilon_0 a^2} \leftarrow$ (4) $\frac{6q}{4\pi\varepsilon_0 a^2} \uparrow$
(5) $\frac{6q}{4\pi\varepsilon_0 a^2} \downarrow$

18.

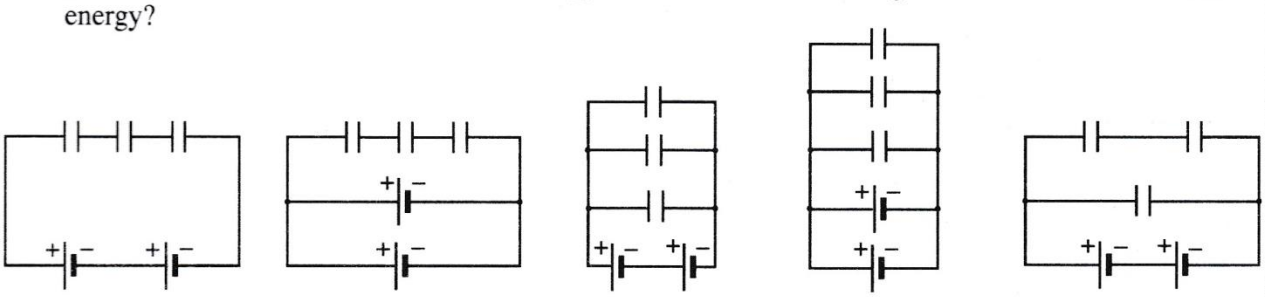

Three capacitors with equal capacitance and two batteries with equal electromotive force (emf) are given to construct a circuit to store energy. Which of the following circuits stores the maximum energy?

(1) (2) (3) (4) (5)

19. When a current of 6 A is flowing through the primary coil of an ideal transformer having power of 60 W, output voltage is 12 V. Select the correct answer which gives the type of the transformer and the current ratio (Primary current : Secondary current).

(1) Step down and 6 : 5 (2) Step down and 5 : 6 (3) Step up and 1 : 2
(4) Step up and 5 : 6 (5) Step up and 6 : 5

20.

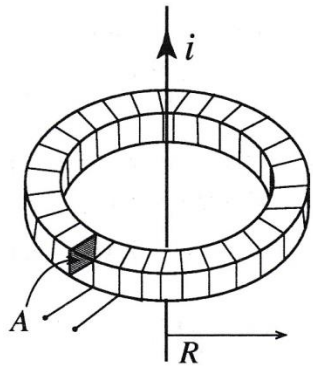

A coil is made by winding N number of turns around a plastic ring of mean radius R and cross sectional area A as shown in the figure. This coil is placed coaxially with a long straight wire carrying a current i. If the rate of change of current through the straight wire is $i_0 \cos \omega t$, which of the following expressions gives the electromotive force (emf) induced in the coil?

(1) $\mu_0 A N i_0 \cos \omega t$ (2) $\mu_0 A N^2 i_0 \sin \omega t$

(3) $\dfrac{\mu_0 A N}{\omega} i_0 \sin \omega t$ (4) $\dfrac{\mu_0 A N}{2\pi R} i_0 \cos \omega t$

(5) $\dfrac{\mu_0 A N}{4\pi^2 R^2} i_0 \cos \omega t$

21.

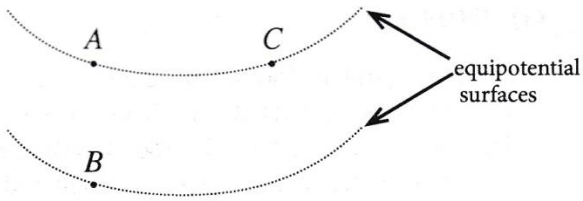

Consider the points A, B, and C on two equipotential surfaces as shown in the figure. When a proton moves from A to B, the electric field does a work of $3{\cdot}2 \times 10^{-19}$ J on it. Charge of an electron is $-1{\cdot}6 \times 10^{-19}$ C. The electric potential differences V_{AB}, V_{BC}, and V_{CA}, respectively, are

(1) 2 V, –2 V, and 0 V
(2) 2 V, –2 V, and 2 V
(3) –2 V, 2 V, and 0 V
(4) 0·5 V, –0·5 V, and 0 V
(5) –0·5 V, 0·5 V, and 0 V

22. A celestial object is located at the mid point of the line joining the centres of the earth and the moon at a certain time. The mass of the moon is 0·0123 times the mass of the earth. Assume that the distance between the centres of the moon and the earth is 60 times the radius of the earth. The acceleration of the object due to the gravity of both the earth and the moon in terms of g is approximately,

(1) $1{\cdot}1 \times 10^{-6} g$ (2) $1{\cdot}1 \times 10^{-3} g$ (3) $3{\cdot}3 \times 10^{-2} g$ (4) $0{\cdot}5\, g$ (5) $1{\cdot}0\, g$

23. The gap of 2 cm between two horizontal plates of surface area 500 cm^2 is filled with an oil having the coefficient of viscosity $0{\cdot}2\,\mathrm{N\,s\,m^{-2}}$. A horizontal force of 5 N is applied to the upper plate while keeping the lower plate at rest. What is the velocity of the middle layer of the oil, if the velocities of the oil layers vary linearly across the gap between the plates?

(1) $2{\cdot}5\,\mathrm{m\,s^{-1}}$ (2) $5\,\mathrm{m\,s^{-1}}$ (3) $10\,\mathrm{m\,s^{-1}}$ (4) $25\,\mathrm{m\,s^{-1}}$ (5) $50\,\mathrm{m\,s^{-1}}$

24. A diode and a resistor are connected in such a way that only two terminals are available for external connections. When a voltage of 1 V is applied across the external terminals, the current through the circuit is 50 mA. When the applied voltage is reversed, the current doubles. What are the forward bias resistance of the diode, and the value of the resistor?

	Resistance (Ω)	
	Diode	Resistor
(1)	0	20
(2)	10	10
(3)	10	20
(4)	20	10
(5)	20	20

25.

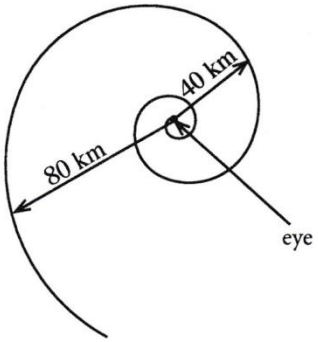

An air mass in a cyclone moves around its eye in a spiral path as shown in the figure. The velocity of the air mass at a radial distance of 80 km from the centre of the eye is $150\,\text{km}\,\text{h}^{-1}$. What could be the velocity of the same air mass at a radial distance of 40 km from the centre of the eye?

(1) $75\,\text{km}\,\text{h}^{-1}$
(2) $150\,\text{km}\,\text{h}^{-1}$
(3) $150\sqrt{2}\ \text{km}\,\text{h}^{-1}$
(4) $300\,\text{km}\,\text{h}^{-1}$
(5) $450\,\text{km}\,\text{h}^{-1}$

26. An analogue multimeter connected to a circuit is shown in the figure. The reading of the multimeter is

(1) 8 Ω
(2) 7 mA
(3) 1·4 V
(4) 7 V
(5) 14 V

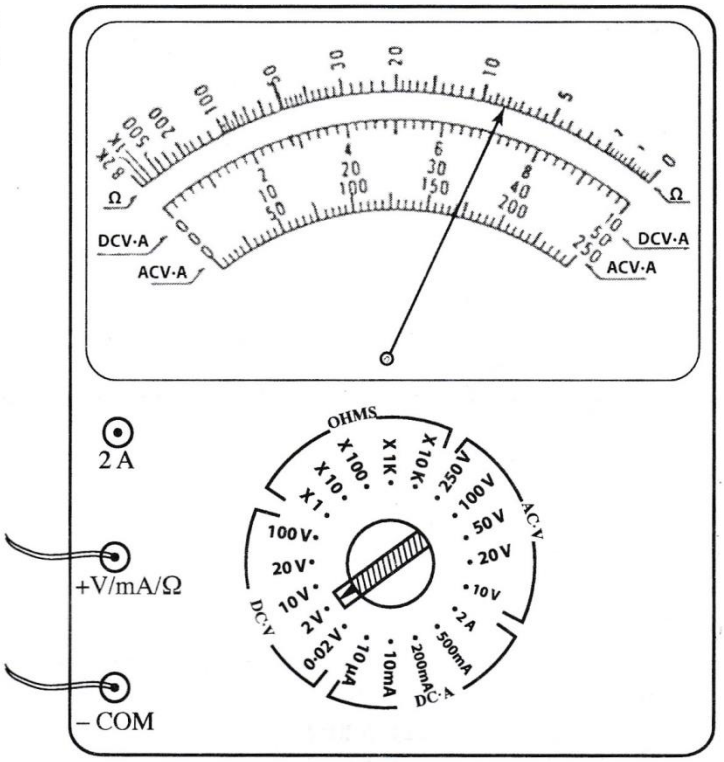

27.

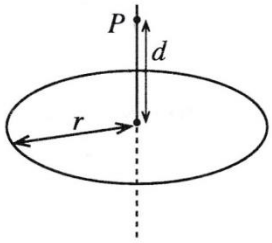

A large number of point charges are uniformly spread out over a non-conducting ring of radius r. If the total charge on the ring is Q, what is the electrostatic potential at point P on the axis of the ring, as shown in the figure?

(1) $\dfrac{Q}{4\pi\varepsilon_0 d}$
(2) $\dfrac{Q}{4\pi\varepsilon_0 r}$
(3) $\dfrac{Q}{8\pi^2\varepsilon_0 rd}$
(4) $\dfrac{Q}{4\pi\varepsilon_0\sqrt{r^2+d^2}}$
(5) $\dfrac{rQ}{4\pi\varepsilon_0 d\sqrt{r^2+d^2}}$

28. The human blood circulatory system consists of about one billion (10^9) capillary vessels each with an average diameter of 8 μm. If the blood is pumped from the heart at a rate of 5 litres per minute, what is the average speed of blood flowing through the capillary vessels in cm per minute?

(1) $\dfrac{1}{32\pi}$
(2) $\dfrac{25}{16\pi}$
(3) $\dfrac{25}{4\pi}$
(4) $\dfrac{125}{16\pi}$
(5) $\dfrac{125}{4\pi}$

29.

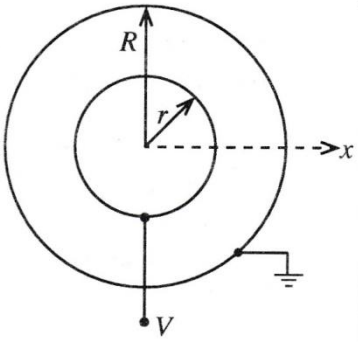

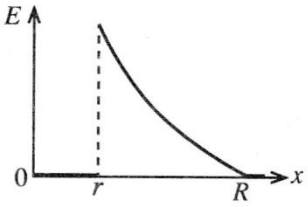

Two thin spherical metallic shells are placed concentrically as shown in the figure. Inner shell is kept at a potential V while the outer shell is grounded. The variation of the electric field E with distance x from the centre is best represented by

(1)

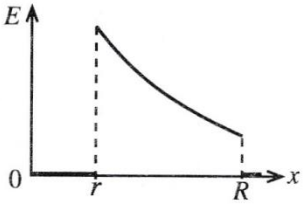

(2)

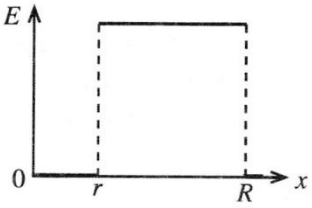

(3)

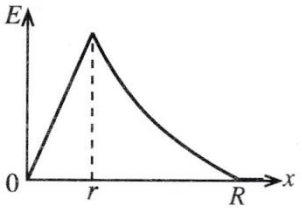

(4)

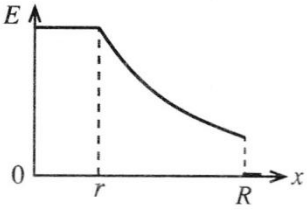

(5)

30.

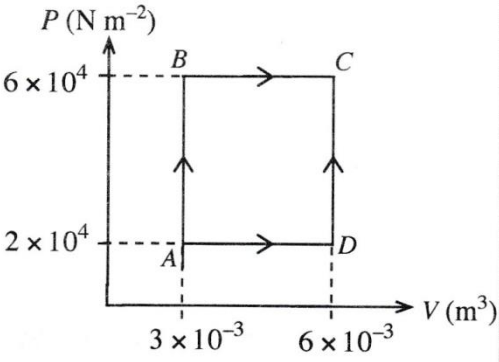

An ideal gas expands from state A to state C along two different paths, ABC and ADC, as shown in the P-V diagram. The heat absorbed by the gas during the processes AB and BC are 200 J and 700 J, respectively. What is the change in internal energy, when the gas expands along the path ADC?

(1) 380 J (2) 520 J
(3) 720 J (4) 880 J
(5) 1080 J

31. A ball is dropped freely to a floor from a height of 1 m. If its speed is reduced by 25% at each bounce, what would be the height the ball reaches after three bounces?

(1) $\frac{3}{4}$ m (2) $\left(\frac{3}{4}\right)^2$ m (3) $\left(\frac{3}{4}\right)^3$ m (4) $\left(\frac{3}{4}\right)^6$ m (5) $\left(\frac{3}{4}\right)^9$ m

32. Part of an orbiting satellite is coated with a metal that has a work function of 5 eV. The Planck constant is $4{\cdot}1 \times 10^{-15}$ eV s and the speed of light is 3×10^8 m s^{-1}. What could be the longest wavelength of incident sunlight that can eject an electron from the metal coating?

(1) 12·3 nm (2) 246 nm (3) 683 nm (4) 800 nm (5) 1230 nm

33. A standard photographic slide has a picture size of 30 mm × 40 mm. An enlarged image of the slide is projected onto a screen 4·0 m away from the projection lens of a 'single-lens slide projector'. If the size of the image on the screen is 1·2 m × 1·6 m, what should be the focal length of the projection lens?

(1) 4·9 cm (2) 9·8 cm (3) 10·2 cm (4) 49 cm (5) 98 cm

34.

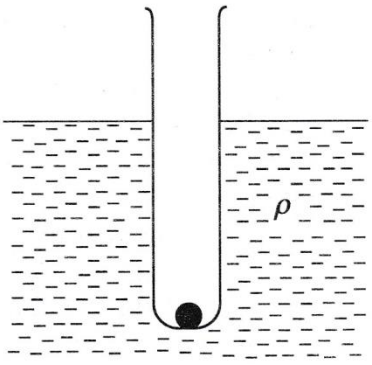

A test tube is made to float upright in a fluid by placing a metal ball at the bottom of the tube as shown in the figure. Total mass of the tube and the ball is m, density of the fluid is ρ, and the cross-sectional area of the tube is A. Effect of surface tension and the viscosity of the fluid can be neglected. If the tube is given a small vertical displacement, what is the period of oscillations of the subsequent motion of the tube?

(1) $2\pi\sqrt{\frac{A\rho g}{m}}$ (2) $2\pi\sqrt{\frac{m}{A\rho g}}$ (3) $2\pi\sqrt{\frac{2m}{A\rho g}}$

(4) $2\pi\sqrt{\frac{m}{2A\rho g}}$ (5) $2\pi\sqrt{\frac{mg}{A^2\rho}}$

35.

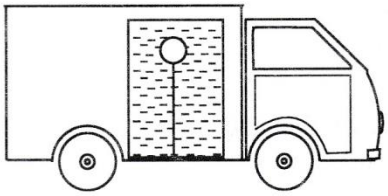

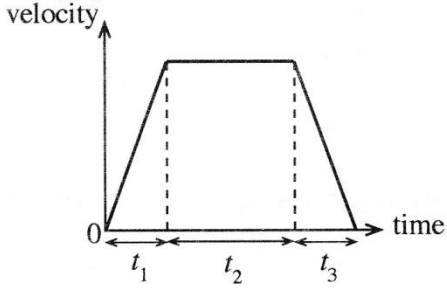

Consider a massless balloon attached to one end of a light string. The other end of the string is attached to the bottom of a water tank which is fixed in a truck as shown in the figure. The balloon is completely submerged in water. The velocity-time graph shows the motion of the truck.

The positions of the balloon and the string inside the water tank during the time intervals t_1, t_2, and t_3 are best represented by

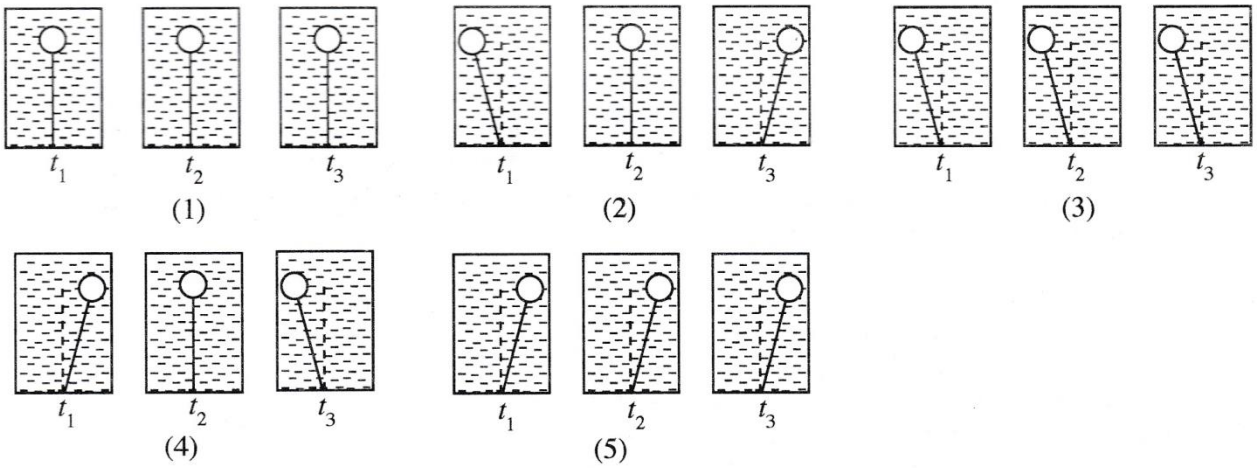

36. Consider four metal balls of same volume placed on a smooth horizontal surface. Mass of each of the first three balls is m while the mass of the fourth ball is $2m$. They are equally separated on a straight line. The first ball moves with speed v and collides with the second ball resulting a series of linear elastic collisions among the balls. After all the collisions, the motion of each ball is best represented by

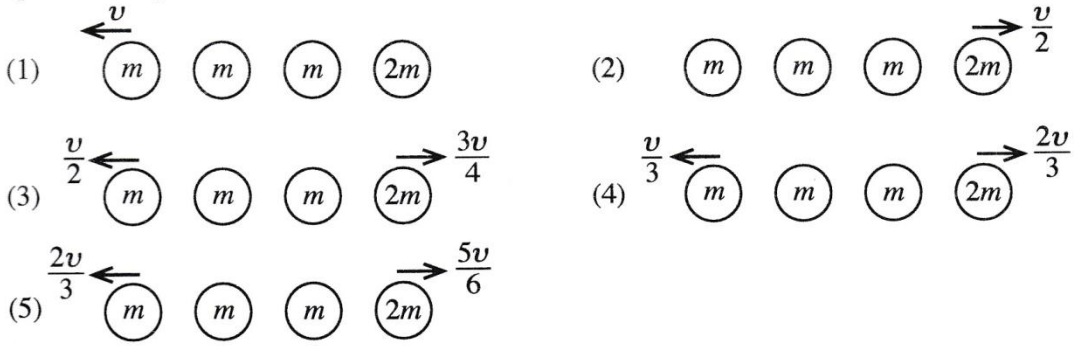

37.

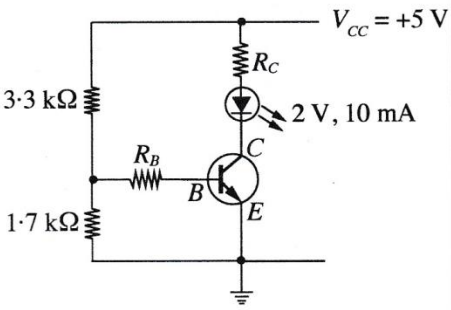

For optimum operation of a light emitting diode (LED), forward voltage and current should be 2 V and 10 mA, respectively. Transistor is having $V_{BE} = 0{\cdot}7\,\text{V}$, current gain $\beta = 100$, and $V_{CE(sat)} = 0{\cdot}1\,\text{V}$. For the circuit shown in the figure, what are the values of R_B and R_C for the optimum operation of the LED?

(1) $R_B = 100\,\Omega$ and $R_C = 1\,\text{k}\Omega$
(2) $R_B = 1\,\text{k}\Omega$ and $R_C = 1\,\text{k}\Omega$
(3) $R_B = 1\,\text{k}\Omega$ and $R_C = 290\,\Omega$
(4) $R_B = 10\,\text{k}\Omega$ and $R_C = 1\,\text{k}\Omega$
(5) $R_B = 10\,\text{k}\Omega$ and $R_C = 290\,\Omega$

38.

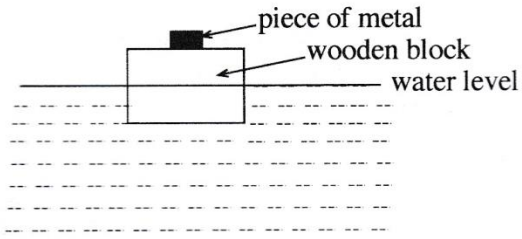

A piece of metal is attached to the top of a rectangular wooden block that floats in water. As shown in the figure, 50% of the volume of the wooden block is submerged in water. **The metal piece and the wooden block have the same mass.** If the wooden block with the metal piece is flipped up side down, what could be the percentage of the volume of the wooden block submerged in water?

(1) Slightly smaller than 50% (2) Much smaller than 50% (3) 50%
(4) Slightly larger than 50% (5) Much larger than 50%

39.

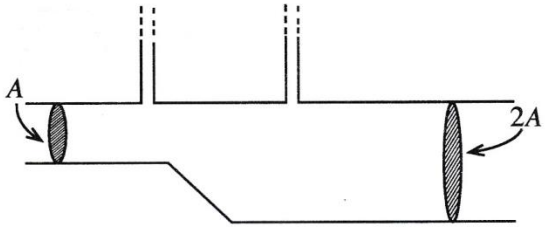

As shown in the figure, an incompressible liquid flows steadily through a horizontal pipe. Two narrow vertical tubes are fixed at two places on the horizontal pipe where the cross-sectional areas are A and $2A$. If the height difference of the liquid columns in the two vertical tubes is h, flow rate of the liquid through the pipe is

(1) $A\sqrt{2gh}$ (2) $A\sqrt{6gh}$
(3) $A\sqrt{\frac{3gh}{2}}$ (4) $2A\sqrt{\frac{gh}{3}}$
(5) $2A\sqrt{\frac{2gh}{3}}$

40.

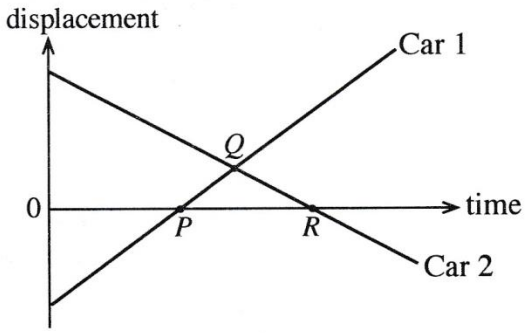

The figure shows the displacement-time graphs for the motion of two cars with respect to a lamp post aside the road. Consider the displacement to the right side of the lamp post as positive. A student has made the following statements regarding the motion of cars relevant to the points P, Q, and R marked on the graph.

(A) Relevant to P: Car 1 coming from left crosses Car 2.
(B) Relevant to Q: Both cars are moving towards the lamp post and cross each other.
(C) Relevant to R: Car 2 coming from right passes the lamp post.

Which of the above statements is/are correct?

(1) Only B (2) Only C (3) Only A and B
(4) Only B and C (5) All A, B, and C

41. A whistling firecracker having a constant whistling frequency is fired vertically upward. It travels initially with an acceleration, then with a deceleration, and finally **blasts before coming to the rest**. An observer at ground directly below the firecracker listens to the whistling sound of the firecracker. Consider the following statements regarding the frequency of the sound heard by the observer.

(A) During the acceleration, it is higher than the whistling frequency and is decreasing with time.

(B) During the deceleration, it is lower than the whistling frequency and is increasing with time.

(C) Just before the blast, it becomes equal to the whistling frequency.

Which of the above statements is/are correct?

(1) Only A (2) Only B (3) Only C
(4) Only A and B (5) Only B and C

42. A metal bowl of mass 700 g contains 1 litre of water at 27 °C. When a steel ball of mass 300 g at 120 °C is dropped into the water in the bowl, the final temperature of water is measured to be 30 °C. Specific heat capacities of steel and water are 500 J kg^{-1} K^{-1} and 4200 J kg^{-1} K^{-1}, respectively. Out of the metals given in the table, what could be the metal that the bowl is made of?

Metal	Specific Heat Capacity ($J\,kg^{-1}\,K^{-1}$)
Aluminium	900
Iron	450
Copper	385
Silver	230
Lead	128

(1) Aluminium (2) Copper
(3) Lead (4) Iron
(5) Silver

43.

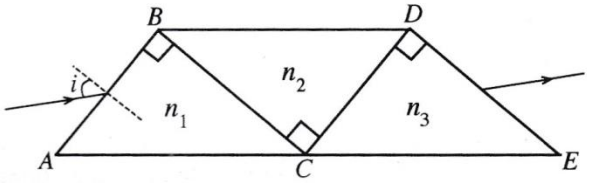

Three right angled prisms of refractive indices n_1, n_2, and n_3 ($n_2 > n_1, n_3$) are arranged very close to each other on a table as shown in the figure. There are no gaps between the contact surfaces of the prisms. A ray entering through the face AB with an incident angle i, refracts at faces AB, BC, CD, and DE, and emerges from the face DE without deviation. The angles of refraction at the faces AB, BC, and CD are r_1, r_2, and r_3, respectively. Which of the following expressions is **incorrect**?

(1) $\sin i = n_1 \sin r_1$ (2) $n_2 \sin r_2 = n_1 \cos r_1$ (3) $\sin i = n_3 \cos r_3$
(4) $n_2 \cos r_2 = n_3 \sin r_3$ (5) $\cos i = n_3 \cos r_3$

44.

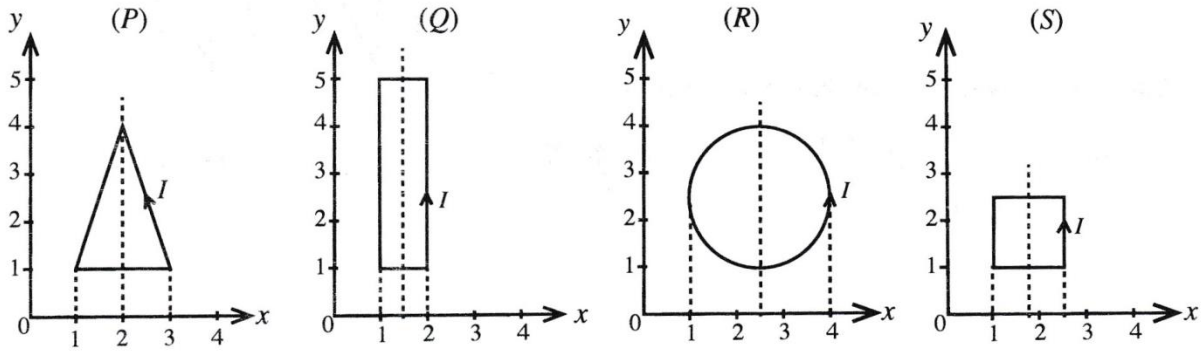

Each of the single turn wire loops placed on xy plane as shown in figures, carries the same current I. A uniform magnetic field is applied along the positive direction of the x-axis. Assume that each wire loop can rotate freely about its symmetric axis perpendicular to the magnetic field. Which choice represents the order of loops that the initial torque acting on them are in descending order?

(1) P, Q, R, S (2) R, Q, P, S (3) Q, P, R, S (4) S, R, Q, P (5) R, Q, S, P

45.

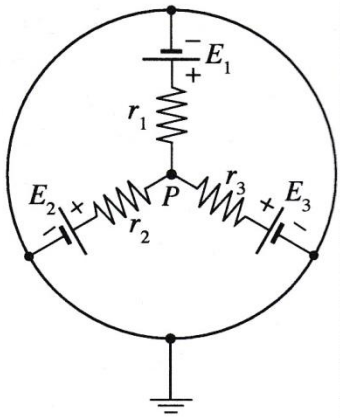

Three cells with electromotive force (emf) E_1, E_2, and E_3, and internal resistances r_1, r_2, and r_3, respectively, are connected as shown in the figure. Which of the following expressions gives the potential at point P of the circuit?

(1) $\dfrac{E_1 + E_2 + E_3}{3}$

(2) $\dfrac{E_1E_2E_3}{E_1E_2 + E_2E_3 + E_3E_1}$

(3) $\dfrac{E_1r_1^2 + E_2r_2^2 + E_3r_3^2}{r_1r_2 + r_2r_3 + r_1r_3}$

(4) $\dfrac{E_1r_2r_3 + E_2r_1r_3 + E_3r_1r_2}{r_1r_2 + r_2r_3 + r_1r_3}$

(5) $\dfrac{E_1r_2r_3 + E_2r_1r_3 + E_3r_1r_2}{r_1r_2r_3}$

46.

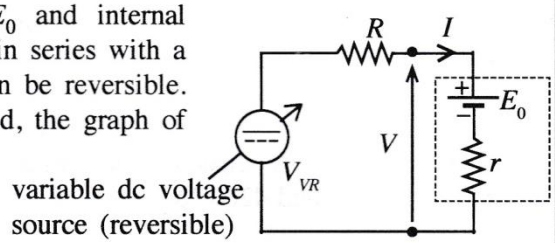

Consider a battery of electromotive force (emf) E_0 and internal resistance r. As shown in the figure, it is connected in series with a resistor R and a variable dc voltage source which can be reversible. When the voltage of the variable source V_{VR} is varied, the graph of I *vs* V is best represented by

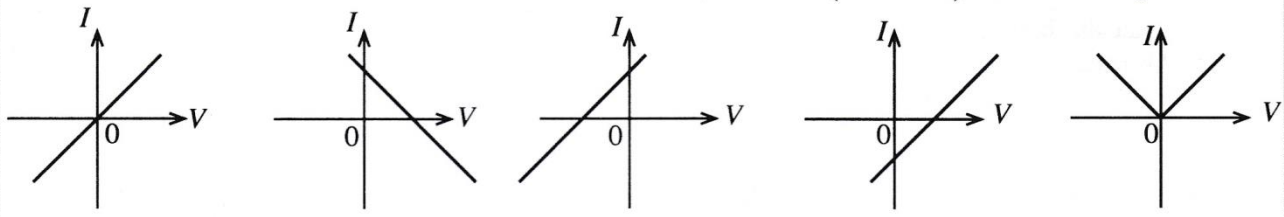

(1) (2) (3) (4) (5)

47.

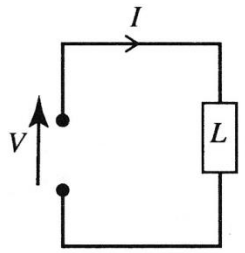

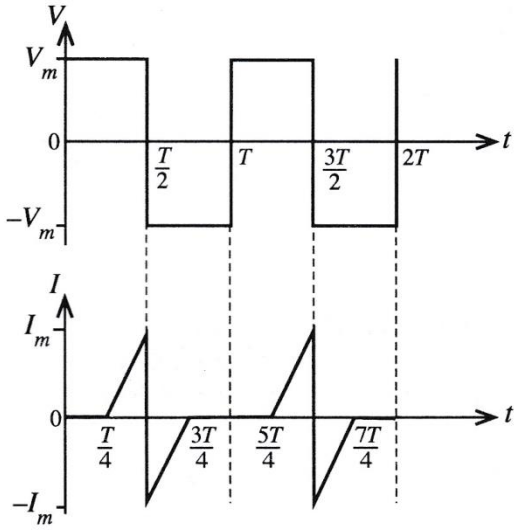

Consider the circuit shown in the figure. The graphs show the waveforms of the applied voltage and the current through the load L.

The average power dissipation of the load is

(1) 0 (2) $\dfrac{V_mI_m}{4}$ (3) $\dfrac{V_m}{\sqrt{2}}\dfrac{I_m}{\sqrt{2}}$ (4) V_mI_m (5) $2V_mI_m$

48.

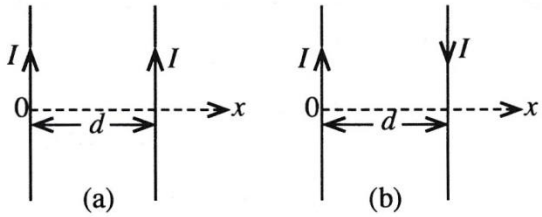

Two long, straight, and parallel wires are placed in free space. Consider the following two cases as shown in the figures.

(a) Wires carry the same current I in the same direction.

(b) Wires carry the same current I in opposite directions.

Consider the direction of the magnetic flux density into the paper as positive. Which pair of graphs best represents, the variation of the magnetic flux density B between the two wires?

(1)
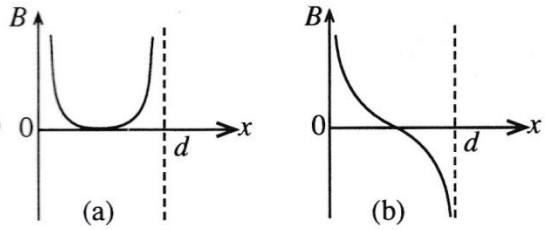

(2)
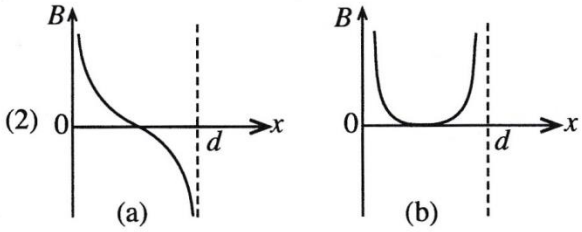

(3)
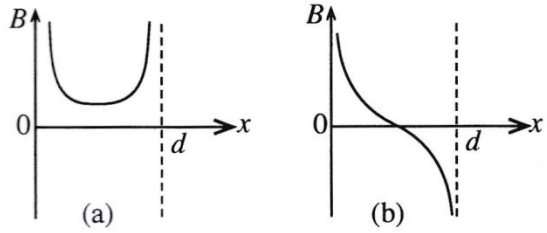

(4)
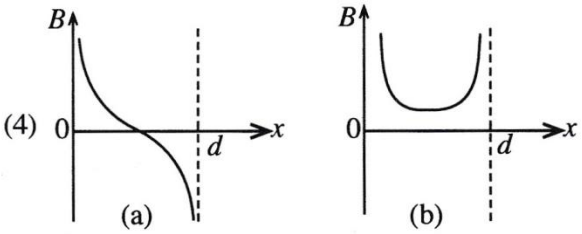

(5)
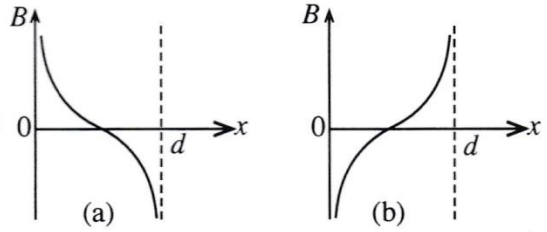

49.

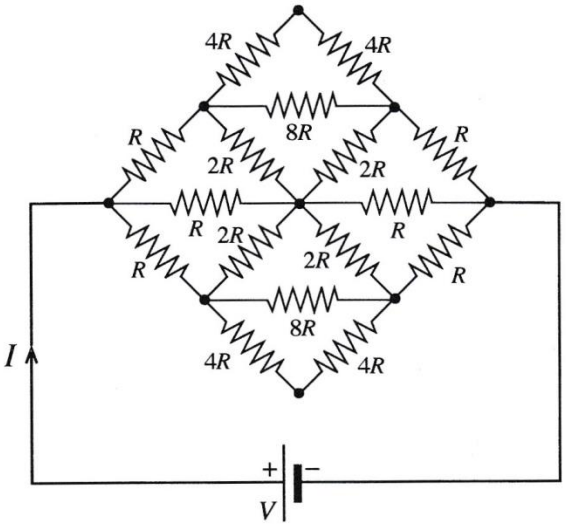

What is the current through the battery of the circuit shown in the figure?

(1) $\frac{V}{8R}$

(2) $\frac{V}{4R}$

(3) $\frac{V}{2R}$

(4) $\frac{V}{R}$

(5) $\frac{2V}{R}$

50.

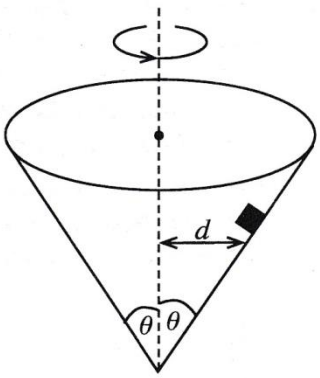

A small object is placed inside a right circular cone with axis vertical and vertex down as shown in the figure. The coefficient of static friction between the inner surface of the cone and the object is μ. What is the maximum angular velocity of rotation of the cone about its axis for the object to be on the inner surface of the cone without slipping at a distance d away from the axis?

(1) $\sqrt{\dfrac{g(\cos\theta - \mu\sin\theta)}{d(\sin\theta + \mu\cos\theta)}}$

(2) $\sqrt{\dfrac{g(\sin\theta - \mu\cos\theta)}{d(\cos\theta + \mu\sin\theta)}}$

(3) $\sqrt{\dfrac{g(\cos\theta + \mu\sin\theta)}{d(\sin\theta - \mu\cos\theta)}}$

(4) $\sqrt{\dfrac{g(\sin\theta + \mu\cos\theta)}{d(\cos\theta - \mu\sin\theta)}}$

(5) $\sqrt{\dfrac{g}{d\tan\theta}}$

***

AL 2019 – Physics (New Syllabus) - Part I -Answers with simplification

01. Fundamental units are m, kg, s, K, A, mole and Cd The answer is..... (2)

02. $F = G\frac{Mm}{r^2}$ $\Rightarrow$ $G = \frac{Fr^2}{Mm}$ $\Rightarrow$

Dimensions of $G = \frac{(\mathrm{M\,L\,T^{-2}})(\mathrm{L})^2}{\mathrm{M}^2} = \mathrm{L}^3\mathrm{M}^{-1}\mathrm{T}^{-2}$ The answer is..... (4)

03. When the transistor is working in saturation mode, the collector current is constant and it is already at ''ON'' position The answer is..... (5)

04.

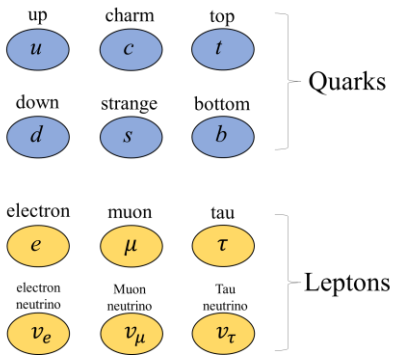

There are six quarks and six leptons The answer is..... (5)

05.

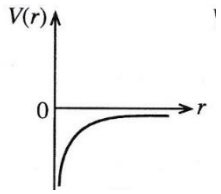

The gravitational potential due to a point mass m, $V(r) = -\frac{Gm}{r}$

The answer is..... (2)

06. Third answer is incorrect because increasing the mercury volume does not increase the range of measurement. But it increases the sensitively of the thermometer.

The answer is..... (3)

07. All the statements are wrong because

(A) Ultrasound energy does not depend on the frequency

(B) Ultrasound cannot ionize materials

(C) Ultrasound cannot be polarized

∴ All are wrong statements The answer is..... (5)

08.

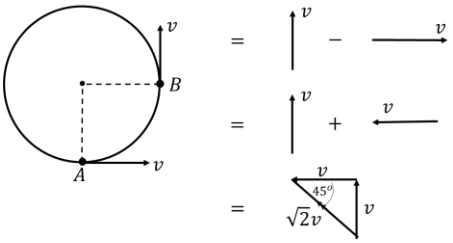

$\Delta\vec{v} = \vec{v}_B - \vec{v}_A$

The answer is..... (4)

09.

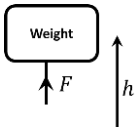

(a) by his hands on the weight

Work done $W = F \times h = (+) \times (+) \Rightarrow \quad (+)$

(b)

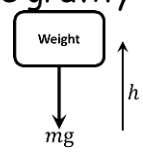

by the gravity on the weight,

Work done $W = mg \times h = (-) \times (+) \Rightarrow \quad (-)$

(c)

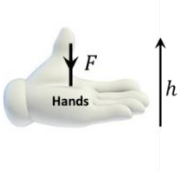

by the weight on his hands

Work done $W = F \times h = (-) \times (+) \Rightarrow \quad (-)$

The answer is..... (3)

10. B is incorrect because pumping frequency is $\frac{E_3 - E_1}{h}$

C is incorrect because E_2 is the metastable energy level

The answer is..... (1)

11. Change of P/ρ is constant with the altitude

$$\therefore v = \sqrt{\gamma P/\rho} = \sqrt{\gamma RT/m} \Rightarrow v \propto \sqrt{T} \Rightarrow \text{as} \quad T \downarrow \quad \text{and} \quad v \downarrow$$

v is dependent only on the temperature.

$\therefore$ statements A and C are correct

The answer is..... (4)

<u>Additional information</u>

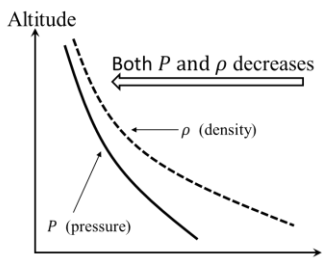

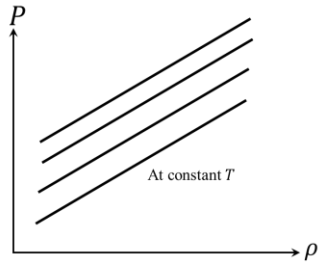

Change of P/ρ is constant with the altitude

12. The energy of the X-rays depends on the high voltage applied, not on the current through the filament. The filament current controls the intensity of the x-rays

The answer is..... (4)

13. At dew point, if the volume of the container is reduced, some of the vapor will condense and the absolute humidity will remain unchanged.

The answer is..... (3)

14.

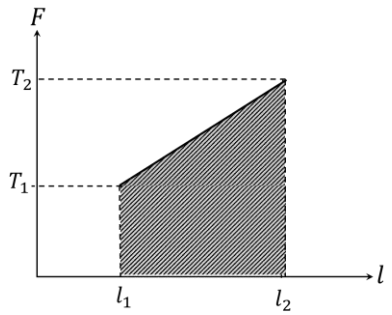

Area under the curve

$$\Delta E = \frac{1}{2}(T_1 + T_2)(l_2 - l_1)$$

The answer is..... (5)

15. $P = \frac{1}{3}\rho\overline{c^2} \quad \Rightarrow \quad \rho = \frac{3P}{\overline{c^2}} = \frac{3\times(1\times10^5\ \mathrm{N\,m^{-2}})}{(2\times10^3\ \mathrm{m\,s^{-1}})^2} = 0.075\ \mathrm{kg\,m^{-3}}$

The answer is..... (2)

16.

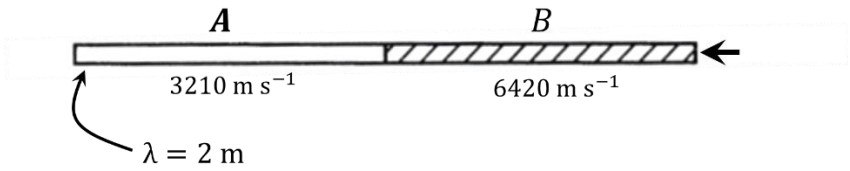

For the rod A

$f = \frac{3210}{2m}$

$\Rightarrow \lambda = \frac{6420}{3210} \times 2\ \mathrm{m} = 4\ \mathrm{m}$

For the rod B

$f = \frac{6420}{\lambda}$

The answer is..... (4)

17.

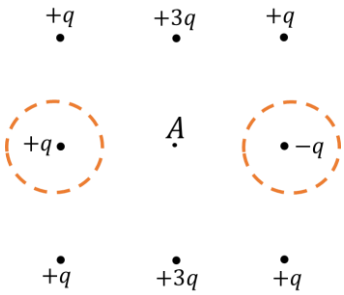

The electric field at point A is only due to $+q$ and $-q$ circled below, because other charges are symmetric around the point A.

∴ the electric field

$$\vec{E} = \frac{q\rightarrow}{4\pi e_0 a^2} + \frac{q\rightarrow}{4\pi e_0 a^2} = \frac{2q\rightarrow}{4\pi e_0 a^2}$$

The answer is..... (1)

18. The energy stored in a capacitor $E = \frac{1}{2}C\,V^2$.

To maximize the energy storage, both C and V should be maximized.
To maximize C, capacitors should be in parallel configuration and to maximize V, the batteries should be in series configuration. The answer is..... (3)

19.

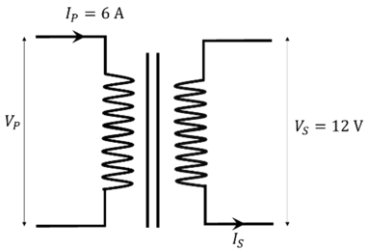

$P = I_P V_P = I_S V_S$

$60 = 6 \times V_P = I_S \times 12$

$\Rightarrow V_P = 10\ \text{V}$ and $I_S = 5\ \text{A}$

$\therefore V_P : V_S = 10 : 12$

$\Rightarrow$ Step Up and $I_P : I_S = 6 : 5$

The answer is..... (5)

20. $B = \frac{\mu_0 i}{2\pi R}$ and magnetic flux through the coil $\Phi_B = BAN = \frac{\mu_0 i}{2\pi R} AN$

It is given that $\frac{\Delta i}{\Delta t} = i_o \cos \omega t$.

$\therefore$ e.m.f. induced $\mathcal{E} = \frac{\Delta \Phi_B}{\Delta t} = \frac{\mu_0 AN}{2\pi R} \frac{\Delta i}{\Delta t} = \frac{\mu_0 AN}{2\pi R} i_o \cos \omega t$ The answer is..... (4)

21.

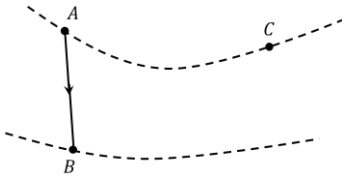

Work done on the proton by the electric field

$2\ e\text{V} = qE \times d = q \frac{V_{AB}}{d} \times d \quad \Rightarrow V_{AB} = 2\ \text{V}$

As A and C are on the equipotential line, $V_{AC} = 0\ \text{V}$ and $V_{BC} = V_{BA} = -2\ \text{V}$ The answer is..... (1)

22.

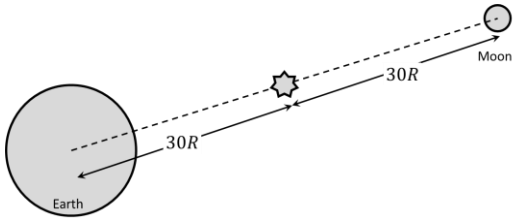

Acceleration (a) of the object is given by

$ma = \frac{GM_e m}{(30R)^2} - \frac{GM_m m}{(30R)^2} = \frac{GM_e m}{(30R)^2} - \frac{G0.0123M_e m}{(30R)^2} = \frac{GM_e m}{R^2}\left[\frac{1-0.0123}{30^2}\right]$

Since $\text{g} = \frac{GM_e}{R^2}$, $a = 0.0011\text{g} = 1.1 \times 10^{-3}\text{g}$ The answer is..... (2)

23.

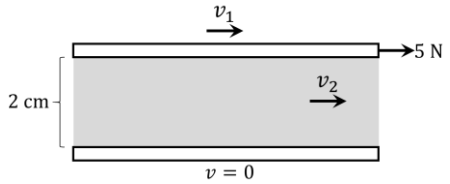

$F = \eta A \frac{(v_1 - v_2)}{d} \quad \Rightarrow \quad 5 = \frac{0.2 \times 500 \times 10^{-4} \times v_1}{2 \times 10^{-2}} \quad \Rightarrow \quad v_1 = 10\ \text{m s}^{-1}$

$\therefore$ the speed at the middle $v_2 = \frac{v_1 + 0}{2} = 5\ \text{m s}^{-1}$ The answer is..... (2)

24. Since there is a current flow through terminals in both biases, resistance and diode must be connected in parallel.
When the diode is reverse biased, current in the circuit is lower as the total resistance is higher.

$1 = 50 \times 10^{-3} \times R \quad \Rightarrow \quad R = 20\ \Omega$

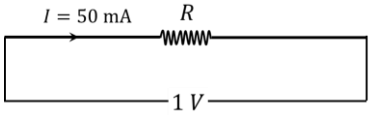

When the diode is forward biased, current in the circuit is doubled.

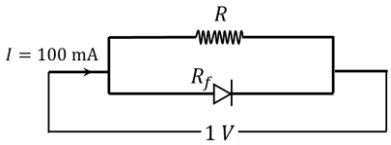

$\Rightarrow \quad R_f = R = 20\ \Omega$

The answer is..... (5)

25. For the air mass, applying the principal of the conservation of angular momentum
$m\, r_{80}^2\, \omega_{80} = m\, r_{40}^2\, \omega_{40}$ and $\omega = {}^{v}/_{r} \Rightarrow \quad r_{80}\, v_{80} = r_{40}\, v_{40}$
$150 \times 80 = v_{40} \times 40 \Rightarrow \quad v_{40} = 300\ \mathrm{km\ h^{-1}}$ The answer is..... (4)

26. According to the figure, 2 V is selected by the indicator, therefore DCV-A scale must be used, and 2 V ⇒ 10 scale divisions
∴ 7 scale divisions $= \frac{7}{10} \times 2\ \mathrm{V} = 1.4\ \mathrm{V}$ The answer is..... (3)

27.

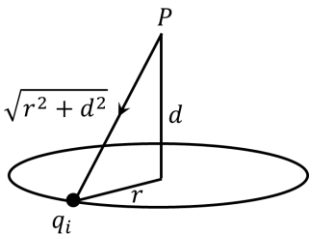

Due to a single point charge q_i , potential at point P;

$$V_i = \frac{q_i}{4\pi\epsilon_o\sqrt{r^2+d^2}}$$

Potential due to all the point charges

$$V = \text{Sum of } (V_i) = \text{Sum of } \left(\frac{q_i}{4\pi\epsilon_o\sqrt{r^2+d^2}}\right)$$

$$\therefore \quad V = \frac{\text{Sum of } (q_i)}{4\pi\epsilon_o\sqrt{r^2+d^2}} = \frac{Q}{4\pi\epsilon_o\sqrt{r^2+d^2}}$$

The answer is..... (4)

28. Volume flow rate

$$\frac{V}{t} = Av \times n$$

$$\frac{5 \times 1000\ \mathrm{cm^3}}{1\ \mathrm{min}} = \pi \times \left(\frac{8}{2} \times 10^{-4}\ \mathrm{cm}\right)^2 \times v \times 10^9$$

$$v = \frac{125}{4\pi}\ \mathrm{cm\ min^{-1}}$$

The answer is..... (5)

29.

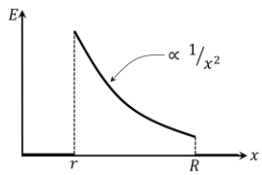

If the Charge on the inner shell is Q
$E = \frac{Q}{4\pi Eox^2}$ for $r < x < R$
$E = 0$ for $x < r$ and $x > R$

The answer is..... (2)

30. Path $AB \Rightarrow \quad \Delta W = 0$ and $\Delta Q = 200\ \mathrm{J} \Rightarrow \therefore \quad \Delta U_1 = \Delta Q - \Delta W = 200\ \mathrm{J}$
Path $BC \Rightarrow \quad \Delta W = P(\Delta V) = (6 \times 10^4\ \mathrm{N\ m^{-2}}) \times (3 \times 10^{-3}\ \mathrm{m^3}) = 180\ \mathrm{J}$
, and $\Delta Q = 700\mathrm{J} \Rightarrow \quad \therefore \quad \Delta U_2 = \Delta Q - \Delta W = 700 - 180 = 520\ \mathrm{J}$
∴ Total change in internal energy through path ABC

$$\Delta U = \Delta U_1 + \Delta U_2 = 200 + 520 = 720 \text{ J}$$

Since ΔU is independent on the path $\Rightarrow (\Delta U)_{ABC} = (\Delta U)_{ADC} = 720$ J

The answer is..... (3)

31.

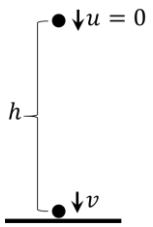

$\downarrow v^2 = u^2 + 2as \Rightarrow v^2 = 0 + 2gh \Rightarrow h = {v^2}/{2g}$

After the 1st bounce $\Rightarrow v' = \frac{3}{4} v$

After the 2nd bounce $\Rightarrow v'' = \frac{3}{4} v' = \left(\frac{3}{4}\right)^2 v$

After the 3rd bounce $\Rightarrow v''' = \frac{3}{4} v'' = \left(\frac{3}{4}\right)^3 v$

$\therefore$ The height after the 3rd bounce

$$h' = {(v''')^2}/{2g} = \left(\frac{3}{4}\right)^6 {v^2}/{2g} = \left(\frac{3}{4}\right)^6 h, \text{ and } h = 1 \text{ m.}$$

$$\therefore h' = \left(\frac{3}{4}\right)^6 \text{m}$$

The answer is..... (4)

32. Photon Energy $E = hf = {hc}/{\lambda}$

To free an electron with the smallest E, kinetic energy should be zero.

E = Work Function + Kinetic Energy

The smallest energy (E) = Work function

5 eV = ${hc}/{\lambda_{longest}}$

$$\therefore \lambda_{longest} = \frac{(4.1\times10^{-15}\ eV\ s)\times(3\times10^{8}\ m\ s^{-1})}{5\ eV} = 2.46 \times 10^{-7} \text{ m}$$

i.e. $\lambda_{longest} = 246$ nm

The answer is..... (2)

33.

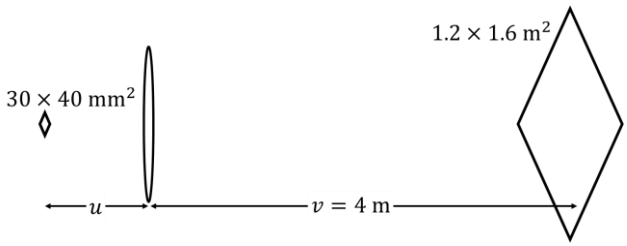

$$\frac{1}{v} - \frac{1}{u} = \frac{1}{f} \Rightarrow \frac{1}{-v} - \frac{1}{u} = \frac{1}{-f} \Rightarrow 1 + \frac{v}{u} = \frac{v}{f} \Rightarrow 1 + m = \frac{v}{f}$$

$$\Rightarrow f = \frac{v}{1+m} = \frac{4 \text{ m}}{1+1.6 \text{ m}/(40\times10^{-3} \text{ m})} = 0.098 \text{ m}$$

i.e. $f = 9.8$ cm

The answer is..... (2)

34.

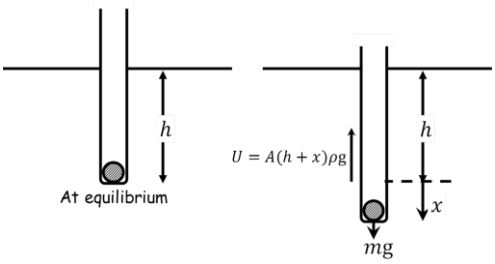

At equilibrium $mg = hA\rho g$

Applying F = m a along ↓ direction for the motion of the tube.

$$m\,a = mg - (h+x)A\rho g = hA\rho g - (h+x)A\rho g$$

$$a = -\left({A\rho g}/{m}\right)x \Rightarrow \omega = \sqrt{{A\rho g}/{m}} \Rightarrow$$

$$T = {2\pi}/{\omega} = 2\pi\sqrt{{m}/{A\rho g}}$$

The answer is..... (2)

35.

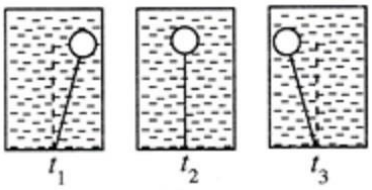

Because of the inertia, as the truck accelerates, the water moves opposite to the direction of acceleration and therefore the balloon moves along the direction of acceleration of the truck.
When there is no acceleration, no motion of water therefore no motion of the balloon.
When decelerates, the water moves along the directions of motion, therefore the balloon moves opposite to the motion of the truck.

The answer is..... (4)

36.

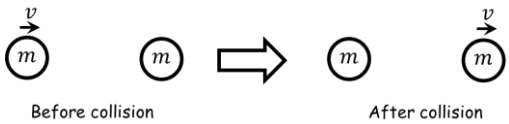

For the 1 st collision, both liner momentum and energy are conserved.

The 2nd collision is similar to the 1 st collision.

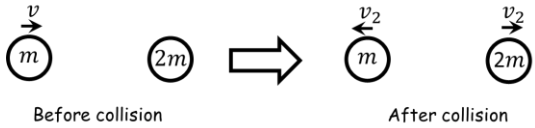

Now consider the 3rd collision

Conservation of linear momentum ⇒ $mv = 2mv_2 - mv_1$
Conservation of energy ⇒ $\frac{1}{2}\,mv^2 = \frac{1}{2}\,2mv_2^2 + \frac{1}{2}\,mv_1^2$
From these two equations $v_1 = {}^{v}/_{3}$ and $v_2 = {}^{2v}/_{3}$

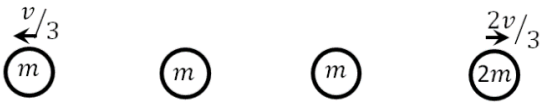

After two more collisions

The answer is..... (4)

(Student can pick the answer without writing these equations, but by checking the total momentum and total energy from the answers as the initial momentum and energy are known.)

37.

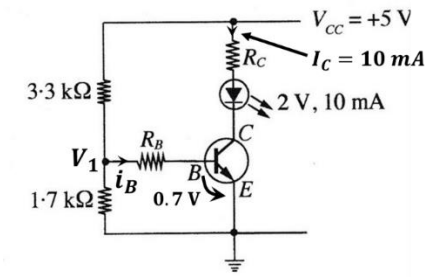

$\beta_{dc} = \frac{I_c}{I_B} \quad \Rightarrow I_B = {}^{I_c}/_{\beta_{dc}} = \frac{10\text{ mA}}{100} = 0.1\text{ mA}$

$V_1 = \dfrac{1.7}{1.7 + 3.3} \times 5 = 1.7\text{ V}$

$V_1 = i_B\ R_B + 0.7$

$1.7 = 0.1 \times 10^{-3} R_B + 0.7 \Rightarrow R_B = 10\text{ k}\Omega$

$R_B = 10\text{ k}\Omega$

$V_{CC} = I_C R_C + 2 + V_{CE(sat)} \quad \Rightarrow \quad R_C = \left(V_{CC} - 2 - V_{CE(sat)}\right) / I_C$

$R_C = (5 - 2 - 0.1) / (10 \times 10^{-3}) = 290\ \Omega$

$\therefore R_B = 10\ \text{k}\Omega$ and $R_C = 290\ \Omega$

The answer is..... (5)

38.

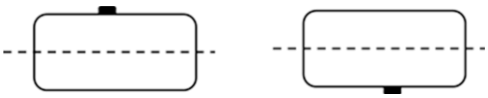

The weight of the both wooden block and the metal piece is balanced by the up thrust.

Since half of the volume of the wooden block is submerged, the up thrust is the weight of water of that volume.
When flipped up side down, since the metal piece is now inside water, the volume of the wooden piece under water should be little less than half of its volume.
$\therefore$ The answer is "slightly smaller than 50%". The answer is..... (1)

39.

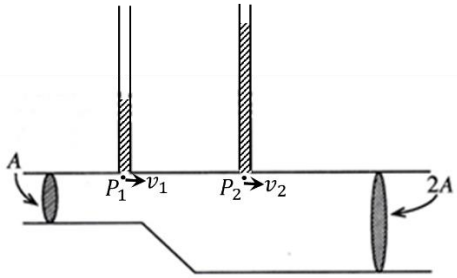

Applying Bernoulli's equation at points with pressure P_1 and P_2

$$P_1 + \frac{1}{2}\rho v_1^2 = P_2 + \frac{1}{2}\rho v_2^2$$

From continuity equation

$\Rightarrow \quad Av_1 = 2Av_2 \quad \Rightarrow \quad v_1 = 2v_2$ i.e. $v_1 > v_2$. $\quad \therefore \quad P_2 > P_1$

$\therefore h\rho g = P_2 - P_1 = \frac{1}{2}\rho v_1^2 - \frac{1}{2}\rho v_2^2 = \frac{3}{2}\rho v_2^2 \quad \Rightarrow \quad v_2 = \sqrt{2gh/3}$

$\therefore$ Flow rate $\quad Q = Av_1 = 2Av_2 = 2A\sqrt{2gh/3}$ The answer is..... (5)

40.

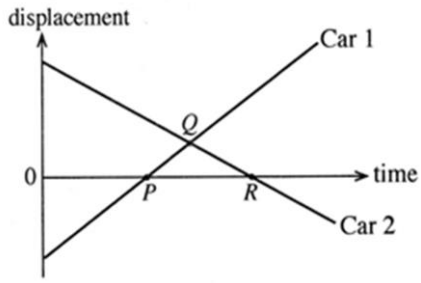

At point P, the 1st car is just passing the post while the 2nd car is somewhere in the right side and moving towards the post.

$\therefore$ Statement A in wrong.
At point Q, both cars cross each other but not moving towards the lamp post. Only car 2 is moving towards the post.
$\therefore$ Statement B is wrong
At point R, the 2nd car is just passing the post and also it is coming from the right side.
$\therefore$ Statement C is Correct The answer is..... (2)

41. Source is moving away from the observer. Therefore, the frequency heard by the observer is less than the whistle frequency.
A is wrong as it says that the observed frequency is larger than whistle frequency.

B is correct as the observed frequency is smaller than the whistle frequency and during the declaration, the relative speed decreases, therefore, the change in frequency decreases.

∴ The observed frequency increases with time towards the whistle frequency.

C is wrong because the fire cracker blast before coming to rest. Therefore, the observed frequency cannot become the whistle frequency.

The answer is..... (2)

42. Heat absorbed by water and the bowl + Heat lost to the surrounding

= Heat lost by metal ball

$0.7 \times C \times 3 + 1 \times 4200 \times 3 + \Delta Q = 0.3 \times 500 \times 90 \Rightarrow C = 428.6 - \Delta Q/2.1$

$\therefore C < 428.6 \Rightarrow$ Silver and lead are not possible because the heat lost is small. ∴ The material of the bowl has to be copper. The answer is..... (2)

43.

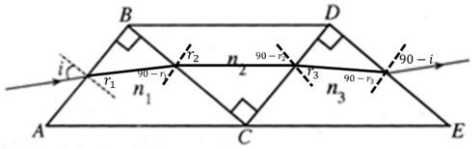

Since incident ray is parallel to emergent ray, emerging angle is $90 - i$,

$\therefore n_3 \sin(90 - r_3) = \sin(90 - i)$

$\Rightarrow n_3 \cos r_3 = \cos i$

The wrong expression is $\sin i = n_3 \cos r_3$

The answer is..... (3)

Alternative Method

At face AB $\Rightarrow \sin i = n_1 \sin r_1$

At face BC $\Rightarrow n_1 \sin(90 - r_1) = n_2 \sin r_2$

$\Rightarrow n_1 \cos r_1 = n_2 \sin r_2$

At face CD $\Rightarrow n_2 \sin(90 - r_2) = n_3 \sin r_3$

$\Rightarrow n_2 \cos r_2 = n_3 \sin r_3$

At face DE $\Rightarrow n_3 \sin(90 - r_3) = \sin(90 - i)$

$\Rightarrow n_3 \cos r_3 = \cos i$

The wrong expression is $\sin i = n_3 \cos r_3$ The answer is..... (3)

44. Torque (τ) applied on a rectangular loop placed in a uniform magnetic field, when the field is perpendicular to the wire.

$\tau = INA \quad \Rightarrow \quad \tau \; \alpha \; A$

This is valid irrespective of the shape of the loop.

List the loop by area.

$A_P = \frac{1}{2} \times 2 \times 3 = 3$, $A_Q = 1 \times 4 = 4$, $A_R = \pi(1.5)^2 = 7$, and $A_S = 1.5 \times 1.5 = 2.25$

i.e area of $R > Q > P > S$ The answer is..... (2)

45.

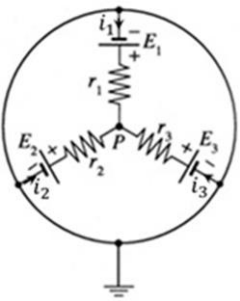

If the potential at P is V, $\Rightarrow i_1 r_1 = E_1 - V$ or

$i_1 = \frac{E_1 - V}{r_1}$

From Kirchhof's law $\Rightarrow \quad i_1 + i_2 + i_3 = 0$

i.e. $\frac{E_1 - V}{r_1} + \frac{E_2 - V}{r_2} + \frac{E_3 - V}{r_3} = 0$

Multiplying by $r_1 r_2 r_3 \Rightarrow \quad (E_1 - V) r_2 r_3 + (E_2 - V) r_1 r_3 + (E_3 - V$

$$\Rightarrow \quad V = \frac{E_1 r_2 r_3 + E_2 r_1 r_3 + E_3 r_1 r_2}{r_1 r_2 + r_2 r_3 + r_1 r_3}$$

The answer is..... (4)

<u>Alternative Way</u>

If $r_1 = 0$, then $V = E_1$. When substituting $r_1 = 0$ in the given answers, only 4th answer will give $V = E_1$. The answer is..... (4)

46.

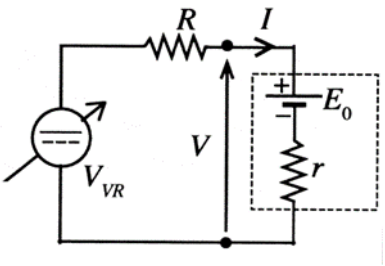

$$V = I\,r + E_0$$

$$\therefore I\,r = V - E_0$$

$$I = \left(\frac{1}{r}\right)V - \frac{E_0}{r}$$

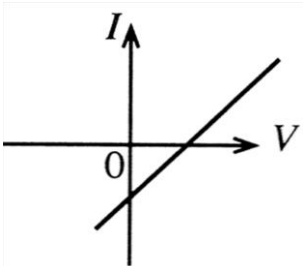

The answer is..... (4)

47. Energy dissipation in a cycle $= V_m\left(\frac{I_m}{2}\right)\left(\frac{T}{4}\right) + (-V_m)\left(\frac{-I_m}{2}\right)\left(\frac{T}{4}\right)$

Average power dissipation $= \frac{2V_m\left(\frac{I}{2}\right)\left(\frac{T}{4}\right)}{T} = \frac{V_m I_m}{4}$

The answer is..... (2)

48. The magnetic flux density produced by a current carrying wire.

$$B = \frac{\mu_0 I}{2\pi d}$$

As d increases B decreases and also B is higher near the wire.

The direction of B is given by the right-hand rule.

The answer is..... (4)

49.

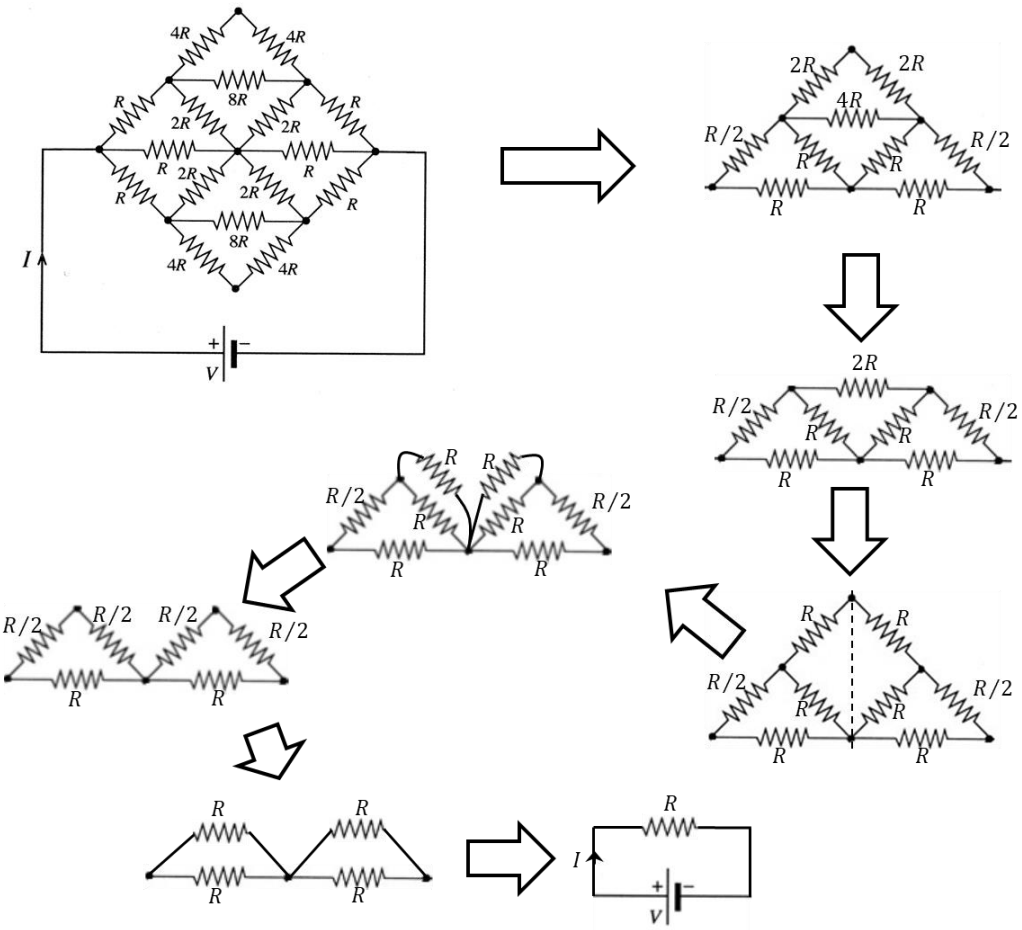

$I = {}^{V}/_{R}$

The answer is..... (4)

50.

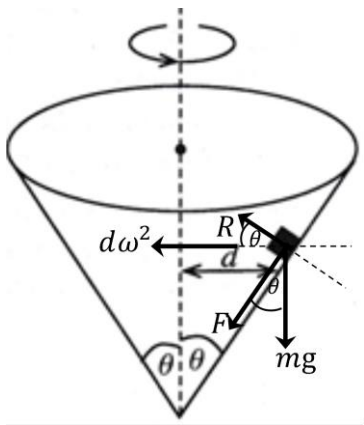

For the motion of the object, applying $F = ma$

Along $R - mg\sin\theta = m\,(d\omega^2\cos\theta)$

Along $F + mg\cos\theta = m(d\omega^2\sin\theta)$

For Static friction $\Rightarrow F \le \mu R$

$$md\omega^2\ \sin\theta - mg\ \cos\theta\ \le\ \mu(mg\sin\theta + md\omega^2\ \cos\theta)$$

$$\omega^2\ \le\ \frac{g}{d}\,\frac{(\cos\theta + \mu\ \sin\theta)}{(\sin\theta - \mu\cos\theta)}$$

$$\omega_{\max} = \sqrt{\frac{g}{d}\,\frac{(\cos\theta + \mu\ \sin\theta)}{(\sin\theta - \mu\cos\theta)}}$$

The answer is..... (3)

සියලු ම හිමිකම් ඇවිරිණි / முழுப் பதிப்புரிமையுடையது / All Rights Reserved]

පැරණි නිර්දේශය/பழைய பாடத்திட்டம்/Old Syllabus

OLD

ශ්‍රී ලංකා විභාග දෙපාර්තමේන්තුව
இலங்கைப் பரீட்சைத் திணைக்களம்
Department of Examinations, Sri Lanka

අධ්‍යයන පොදු සහතික පත්‍ර (උසස් පෙළ) විභාගය, 2019 අගෝස්තු
கல்விப் பொதுத் தராதரப் பத்திர (உயர் தர)ப் பரீட்சை, 2019 ஓகஸ்ற்
General Certificate of Education (Adv. Level) Examination, August 2019

09.08.2019 / 0830 – 1030

භෞතික විද්‍යාව I
பௌதிகவியல் I
Physics I

01 E I

පැය දෙකයි
இரண்டு மணித்தியாலம்
Two hours

All the other questions are same as for NEW syllabus except for the following

4. Power generation by nuclear fusion is challenging due to
(1) limited abundance of light nuclei.
(2) difficulty in disposing the nuclear waste.
(3) emission of harmful radiation.
(4) difficulty in controlling the nuclear reaction.
(5) inability in achieving necessary reaction conditions.

18.

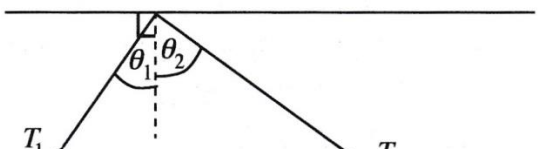

Two objects of masses m_1 and m_2 ($< m_1$) having charges q_1 and q_2, respectively, are suspended by two light strings. At equilibrium, objects are in the same horizontal line as shown in the figure. Which of the following choices is true for the equilibrium of the system?

(1) $T_1 = T_2,\ \theta_1 = \theta_2$
(2) $T_1 = T_2,\ \theta_1 > \theta_2$
(3) $T_1 > T_2,\ \theta_1 < \theta_2$
(4) $T_1 > T_2,\ \theta_1 > \theta_2$

AL 2019 – Physics (Old Syllabus) - Part I -Answers with simplification

4. In fusion, to overcome the repelling force between atoms that are getting close enough to "fuse", there must be extreme temperature and pressure, like in the Sun.

The answer is..... (5)

18.

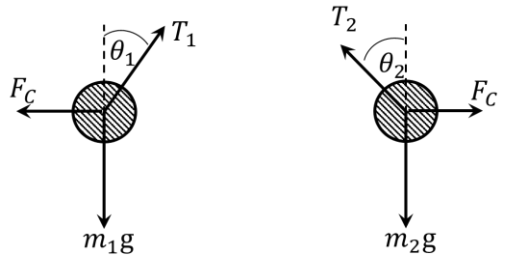

$T_1 \cos\theta_1 = m_1 g$ $\qquad$ $T_2 \cos\theta_2 = m_2 g$

$T_1 \sin\theta_1 = T_2 \sin\theta_2$

$m_1 g \tan\theta_1 = m_2 g \tan\theta_2$

$\frac{\tan\theta_1}{\tan\theta_2} = \frac{m_2}{m_1} < 1$ $\qquad$ as $\qquad$ $m_1 > m_2$

$\Rightarrow \tan\theta_1 < \tan\theta_2 \quad \Rightarrow \therefore\ \theta_1 < \theta_2 \quad \Rightarrow \quad \sin\theta_1 < \sin\theta_2 \quad \Rightarrow \quad \therefore\ T_1 > T_2$

$\therefore$ Answer $\quad T_1 > T_2,\ \theta_1 < \theta_2$

The answer is..... (3)

21.

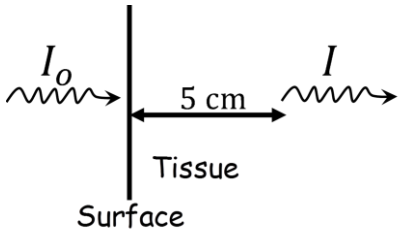

Total loss $= 2\ \text{dB cm}^{-1} \times 5\ \text{cm} = 10\ \text{dB}$

$-10\ \text{dB} = 10\ \log\left(\frac{I}{I_0}\right)$

$-1 = \log\left(\frac{I}{I_0}\right) \quad \Rightarrow \quad \frac{I}{I_0} = 10^{-1} \quad \Rightarrow \quad I = 1\ \text{mW cm}^{-2}$

The answer is..... (1)

22. At the joint between the strings there will be reflection as well as transmittance.

- In reflection the phase changes by π.
- Along the heavy string wave transmits with less amplitude and without change in phase.
- The wave reflects back in the light string with more amplitude compared to that of the transmitted wave.

The answer is..... (2)

ශ්‍රී ලංකා විභාග දෙපාර්තමේන්තුව

,yq;ifg; guPl;irj; jpizf;fsk;

අ.පො.ස. (උ.පෙළ) විභාගය/ f.ngh.j. (cau; ju)g; guPl;ir - 2019

නව සහ පැරණි නිර්දේශ/ Gjpa kw;Wk; gioa ghlj;jpl;lk;

විෂයය අංකය ghl ,yf;fk;	01	විෂයය ghlk;;	භෞතික විද්‍යාව

ලකුණු දීමේ පටිපාටිය/Gs;sp toq;Fk; jpl;lk;

I පත්‍රය/gj;jpuk; I

ප්‍රශ්න අංකය tpdh ,y.	පිළිතුරු අංකය tpil ,y.	ප්‍රශ්න අංකය tpdh ,y.	පිළිතුරු අංකය tpil ,y.	ප්‍රශ්න අංකය tpdh ,y.	පිළිතුරු අංකය tpil ,y.	ප්‍රශ්න අංකය tpdh ,y.	පිළිතුරු අංකය tpil ,y.	ප්‍රශ්න අංකය tpdh ,y.	පිළිතුරු අංකය tpil ,y.
01.	2	11.	4	21.	1	31.	4	41.	2
02.	4	12.	4	22.	2	32.	2	42.	2
03.	5	13.	3	23.	2	33.	2	43.	3
04.	5	14.	5	24.	5	34.	2	44.	2
05.	2	15.	2	25.	4	35.	4	45.	4
06.	3	16.	4	26.	3	36.	4	46.	4
07.	5	17.	1	27.	4	37.	5	47.	2
08.	4	18.	3	28.	5	38.	1	48.	4
09.	3	19.	5	29.	2	39.	5	49.	4
10.	1	20.	4	30.	3	40.	2	50.	3

✪ **විශේෂ උපදෙස්/ tpNrl mwpTWj;jy; :**

එක් පිළිතුරකට/ xU rupahd tpilf;F 01 ලකුණු බැගින්/Gs;sp tPjk;

මුළු ලකුණු/nkhj;jg; Gs;spfs; 1 × 50 = 50

1.

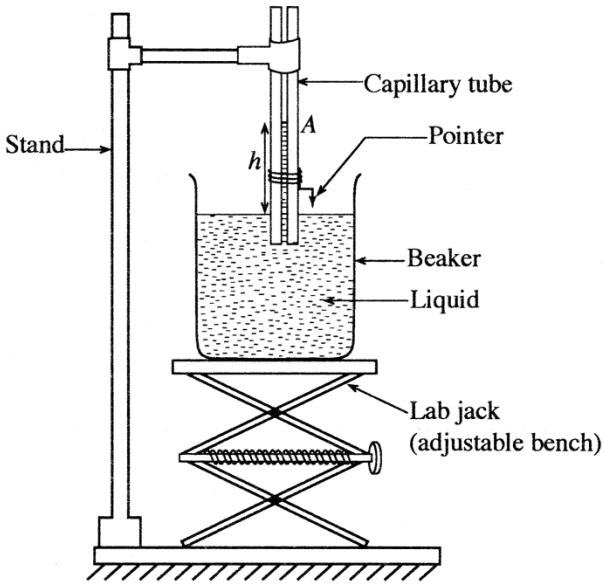

Figure (1)

An experimental setup used in a school laboratory to determine the surface tension of a liquid is shown in figure (1).

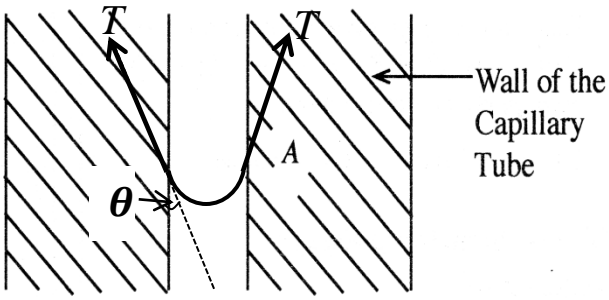

Figure (2)

(*a*) (i) Figure (2) shows the enlarged view of the vertical cross section of the capillary tube along the axis. Draw the meniscus of the liquid inside the capillary tube and indicate the surface tension T, and the contact angle θ between the liquid and the glass surface of the capillary tube in this figure.

Drawing the meniscus correctly .....**(01)**

Indicating T (at least one) with an arrow in correct direction .....**(01)**

Indicating the contact angle θ .....**(01)**

(ii) If the height of the liquid column in the capillary tube, the inner radius of the capillary tube, and the density of the liquid are h, r, and ρ, respectively, obtain an expression for $h\rho g$ in terms of T, r, and θ.

$$(2\pi r)T\cos\theta(=mg) = (\pi r^2)h\rho g$$ .....**(01)**

$$h\rho g = \frac{2T\cos\theta}{r}$$ .....**(01)**

(No Mark only for writing this equation)

Alternative Method

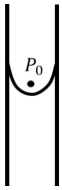

$$P_0 - \frac{2T}{(r/\cos\theta)} + h\rho g = P_0$$ .....**(01)**

$$h\rho g = \frac{2T\cos\theta}{r}$$ .....**(01)**

(iii) Clearly writing the assumption made, show that the equation obtained in (ii) above can be reduced to $h = \frac{2T}{r\rho g}$.

The contact angle between the glass and the liquid should be very small or zero. .....**(01)**

For small $\theta \rightarrow \cos\theta \approx 1$ **OR** $h\rho g = {}^{2T}/_{r}$ .....**(01)**

(iv) In order to satisfy the assumption mentioned in (iii) above for a given liquid, write down the experimental procedure that should be followed in **the correct order**.

Wash/clean the capillary tube with a base first, then with an acid, and finally with pure water. (Then dry the tube) .....**(02)**

(Only for the correct answer with correct order)

(v) Before taking the readings required to determine the height h, what is the adjustment to be made in the experimental setup shown in figure (1)?

Raising the lab jack until the pointer just touches the liquid surface.

.....**(02)**

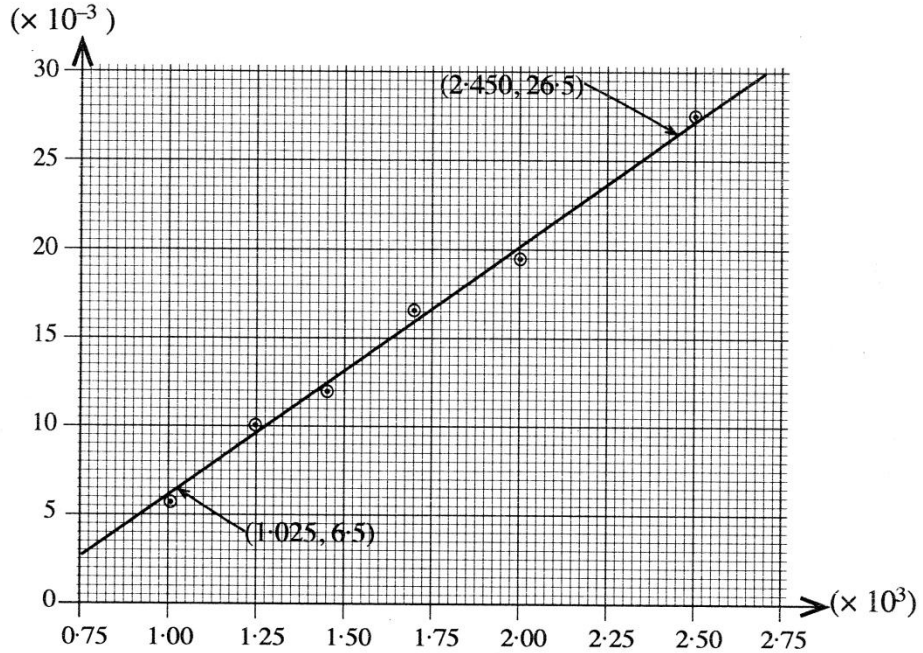

(*b*) The following graph shows the experimental data (in SI units) obtained using 6 capillary tubes with different radii to determine the surface tension of water.

(i) Considering the equation in (*a*)(iii) above, identify and write down the independent variable (x) and the dependent variable (y) of the graph.

x: ${}^{1}/_{r}$ .....**(01)**

y: h .....**(01)**

(ii) Determine the surface tension of water using the graph and state the answer with SI units. (Density of water is 1000 kg m^{-3}.)

Gradient $m = \frac{(26.5-6.5)\times10^{-3}}{(2.450-1.025)\times10^{3}} = 1.404 \times 10^{-5}\ m^2$ .....**(01)**

$m = {}^{2T}/_{\rho g}$ **OR** $T = {}^{m\rho g}/_{2}$ .....**(01)**

$\therefore T = \frac{1.404\times10^{-5}\times1000\times10}{2}$ **(For the correct substitution)**.....**(01)**

$T = 7.02 \times 10^{-2}\ N\ m^{-1}$ **OR** $kg\ s^{-2}$ $[(7.00 - 7.02) \times 10^{-2}]$ .....**(02)**

(01 Mark for the correct answer and 01 Mark for the correct unit.
If only the unit is written without workout, no marks)

(iii) What would happen to the capillary rise if soap water is used instead of water? Briefly explain the answer.

∴ The capillary rise would be smaller compared to the water when soap water is used. .....**(01)**

The surface tension of water is reduced when soap is added .....**(01)**

2.

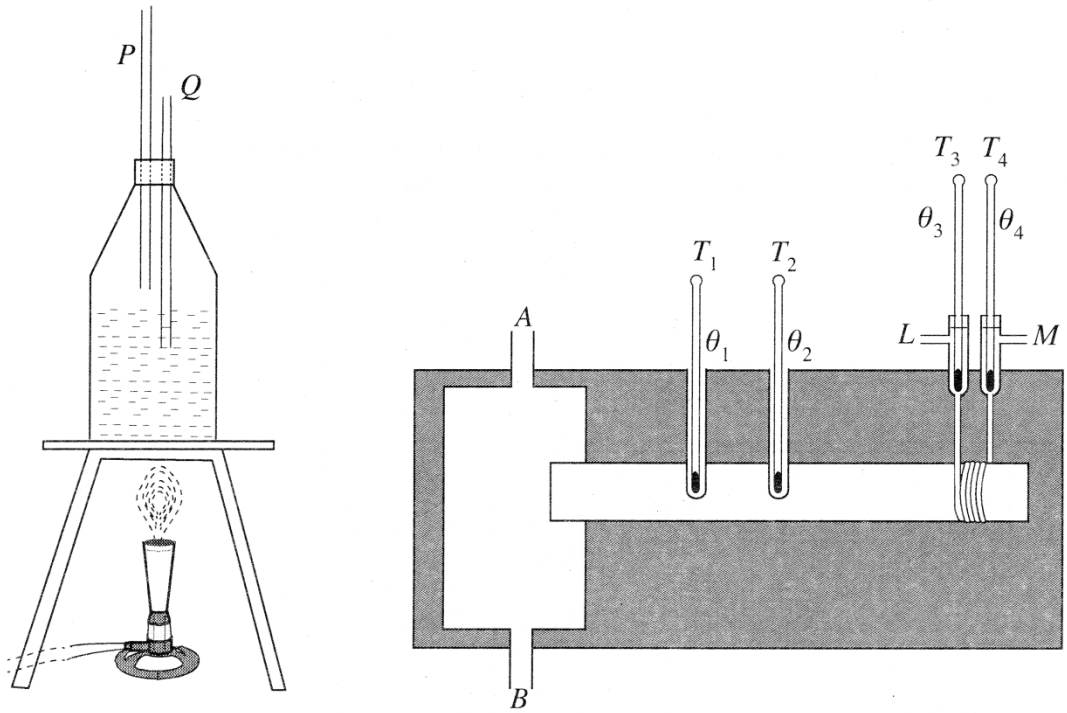

An incomplete diagram of an experimental setup to determine the thermal conductivity of a metal by the Searle's method is shown below.

(*a*) What are the purposes of inserting tubes *P* and *Q* into the steam generator?

P: To supply steam .....**(01)**

Q: To control the pressure **OR** to maintain the pressure inside the steam generator at the atmospheric pressure .....**(01)**

(*b*) Proper connections of steam and water supply to Searle's apparatus are necessary to obtain the accurate result. ~~Accor~~dingly, select each connection and give reasons.

(i) Steam supply (A or B): A .....**(01)**

Reason:

As steam is less dense than the air, it will fill the chamber before leaving through B **OR**

If B in connected, steam will leave out through A, without filling the chamber as steam is less dense. **OR**

Steam should be in contact with the rod throughout the experiment.

OR

Condensed water may block B, if it is connected through B

OR

To make sure one end of the rod reaches the steam temperature

(For any correct reason) ……**(01)**

(ii) Water supply (L or M): M ……**(01)**

Reason:

To get large difference between the temperatures of the thermometers T_3 and T_4 **OR**

To ensure the maximum heat absorption by water

OR

To achieve the steady state quickly

(For any correct reason) ……**(01)**

(*c*) State **three** more measuring instruments needed in this experiment and briefly state the specific measurement taken by each of them.

For any three correct instruments

Instrument	Measurement
Vernier Caliper	Diameter of the rod / Separation between T_1 and T_2 (in the rod)
Stopwatch	Time taken to collect water (at steady state)
Electronic/ 3 beam/ 4 beam balance	Mass of the water collected (at steady state)
Meter Ruler	Separation between T_1 and T_2 (in the rod)

nts with correct specific Measurement/s……(03)

(*d*) The separation between the thermometers T_1 and T_2 is 8·0 cm. If the constant temperature readings of T_1 and T_2 are 73·8 °C and 59·2 °C, respectively, calculate the temperature gradient.

Temperature gradient $= \frac{73.8-59.2}{8\times10^{-2}} = \frac{14.6}{8\times10^{-2}}$ ……**(01)**

$= 182.5\ ^\circ\text{C m}^{-1}$ **OR** $182.5\ \text{K m}^{-1}$ …… **(01)**

(*e*) Does this temperature gradient vary along the rod? Briefly explain the answer.

No ……**(01)**

Because the rod in lagged (Insulated) ……**(01)**

(*f*) At thermal steady state, the difference in thermometer readings of T_3 and T_4 is 9·5 °C and the flow rate of water is 120 g per minute. Calculate the rate of heat absorption by water. (Specific heat capacity of water is 4200 J kg^{-1} K^{-1}.)

Absorption Rate $= Q/t = \frac{ms\theta}{t} \rightarrow \frac{m}{t} \times s \times \theta = \frac{0.12}{60} \times 4200 \times 9.5$ ……**(01)**

$= 79.77$ W (79.8 W) ……**(01)**

(*g*) If the cross-sectional area of the rod is 12·0 cm^2, calculate the thermal conductivity of the metal and state the answer with SI unit.

$Q/_t = K.A.\frac{\theta_1-\theta_2}{l}$ **OR** $79.8 = K \times 12 \times 10^{-4} \times 182.5$ .....**(01)**

$K = 364.4$ $W\,m^{-1}K^{-1}$ $[364.2 - 364.4]$ .....**(02)**

(1 Mark for the correct answer and 1 Mark for the correct unit. If only the unit is written without workout, no marks. No mark for the unit $W\,m^{-1}\,{}^{o}C^{-1}$)

(*h*) Is it possible to use the Searle's method to find thermal conductivity of a poor conductor? Briefly explain the answer.

No. .....**(01)**

Heat flow through the axial direction of the rods is not possible/ not sufficient

OR

Temperature difference/gradient between the thermometers T_1 and T_2 is not measurable

OR

Temperature difference between the thermometers T_3 and T_4 is not measurable.

(For any correct explanation) .....**(01)**

3. A standard spectrometer, a glass prism, and a monochromatic light source are used to determine the refractive index of the glass.

(*a*) A few necessary adjustments are to be done to the spectrometer before starting to take measurements.

(i) What is the adjustment that should be done to the eyepiece?

Eye piece should be adjusted to obtain a <u>clear view of the cross wires</u>

.....**(01)**

(ii) Telescope is pointed to a distant object and it is adjusted until a clear image of the object is formed on the cross wires. What is the purpose of this adjustment?

To <u>receive parallel beam/rays of light</u>. .....**(02)**

(iii) What is the adjustment that should be done to the slit of the collimator?

The slit should be adjusted to be <u>narrow</u> and vertical, (and illuminated by a light source.) .....**(01)**

(iv) The telescope is brought in line with the collimator. Then the collimator is adjusted until a sharp image of the slit is formed on the cross wires. What is the purpose of this adjustment?

<u>To obtain a parallel beam/rays of light</u> from the collimator/to the telescope.

.....**(02)**

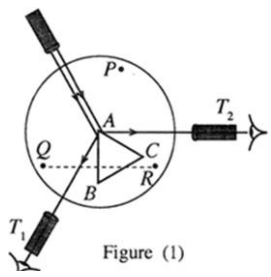

Figure (1)

(*b*) In order to level the prism table, the prism is placed as shown in figure (1) and the screws P, Q, and R are adjusted.

(i) When the telescope is at position T_1, the screw Q is adjusted to obtain a symmetric image of the slit on the cross wires. When the telescope is moved to the position T_2, which screw should be adjusted to get a symmetric image of the slit?

Screw P ……..……..…….**(01)**

(ii) A student stated that the levelling of the prism table could easily be done using a spirit level. Is this statement correct? Briefly explain the answer.

No. …….**(01)**

Prism table should be leveled parallel to the optical axis of the collimator and the telescope, not to level parallel to the horizontal / to the table.

OR

Purpose of leveling the prism table is to make it parallel to the light beam of the collimator and the telescope, not to the horizontal.

OR

Leveling the prism table parallel to the horizontal will not make it parallel to the light beam of the collimator and the telescope. **(For any correct explanation) ….(01)**

(*c*) When the telescope is at positions T_1 and T_2, the readings of the spectrometer are 279° 58′ and 38° 02′, respectively. Note that the telescope passes the zero of the main scale when it is moved from T_1 to T_2. Calculate the prism angle A.

$2A = 360° - T_1 + T_2 = 360° - 279°\,58' + 38°\,02'$ ……..…….**(01)**

$= 118°\,04'$

$A = 59°\,02'$ ……..…….**(01)**

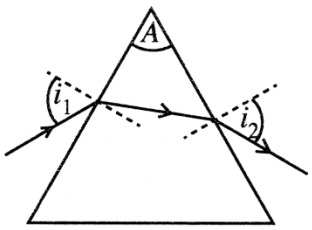

Figure (2)

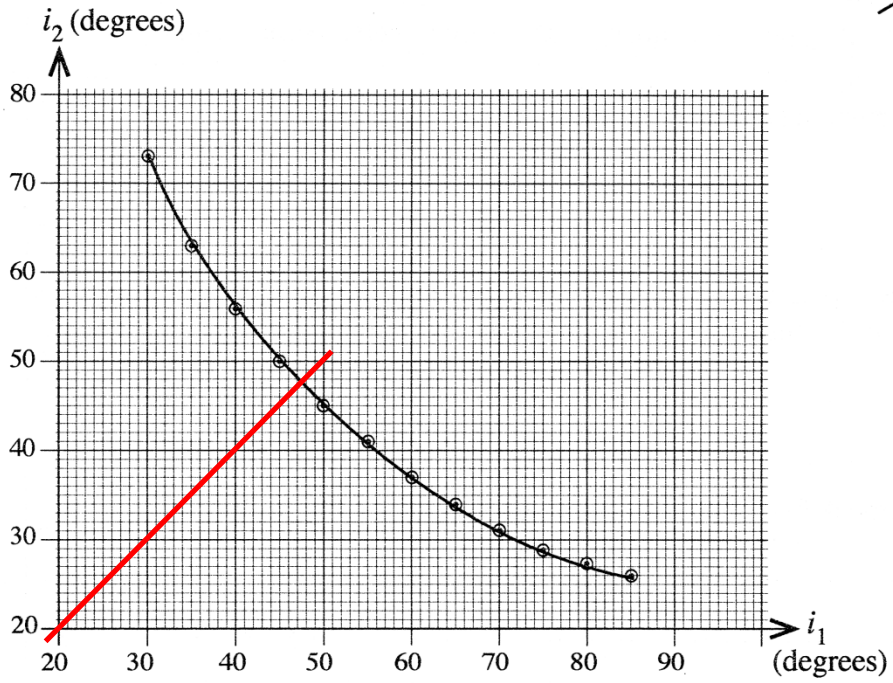

(*d*) To determine the angle of deviation of a light ray by the given glass prism, a student measured the incident and emergent angles i_1 and i_2, respectively, as shown in figure (2). The graph shows the variation of i_2 with i_1.

(i) Write down an expression for the angle of deviation d, in terms of the prism angle A, and the angles i_1 and i_2.

$$d = (i_1 + i_2) - A$$ .....**(02)**

(ii) Determine the minimum angle of deviation D by using the graph.

From the graph $i_1 = i_2 = i$ **OR** Correct line as indicated in the graph .....**(01)**

$i = 47.5°$ **OR** $47^o\,30'$ **OR** $47°$ **OR** $48°$ .....**(01)**

Minimum angle of deviation $\Rightarrow D = 2i - A$ .....**(01)**

$= 2 \times (47.5°) - 59^o 02'$ .....**(01)**

$= 35°\,58'$ ($34°\,58'$ **OR** $36°\,58'$) .....**(01)**

(iii) Calculate the refractive index of the glass that the prism is made of.

$$n = \frac{\sin\left(\frac{A+D}{2}\right)}{\sin\left(A/2\right)} = \frac{\sin\left(\frac{59°\,02' + 35°\,58'}{2}\right)}{\sin\left(\frac{59°\,02'}{2}\right)}$$ .....**(01)**

$= 1.49$ (1.48 - 1.51) .....**(01)**

Alternative method

$$n = \frac{\sin i}{\sin r} = \frac{\sin 47°\,30'}{\sin 29°\,31'}$$ .....**(01)**

$= 1.49$ (1.48 – 1.51) .....**(01)**

4.

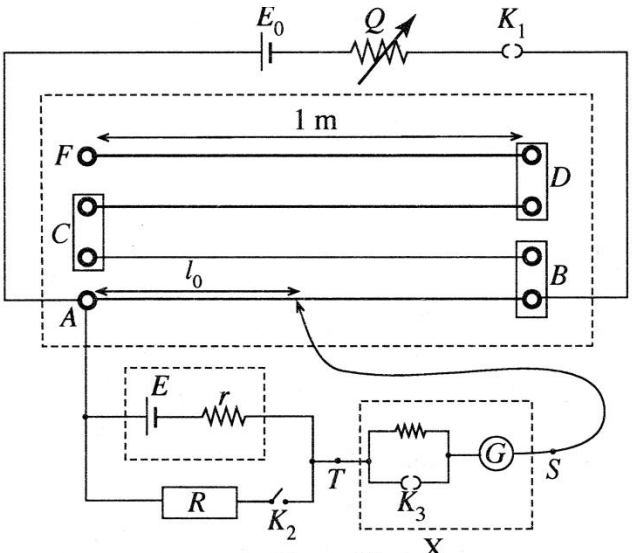

Figure (1)

Figure (1) shows an experimental setup of a potentiometer with a 4 m long wire, that can be used to determine the internal resistance r of a given cell with electromotive force (emf) E ($< E_0$).

(*a*) State **two** possible qualities of a potentiometer wire that affect the accuracy of measurements.

Non-uniformity / Uniformity of the potentiometer wire. .....**(01)**

Temperature dependence of the resistance of the potentiometer wire **OR**
Temperature coefficient of the resistance of the potentiometer wire .....**(01)**

(*b*) Can the potentiometer shown in figure (1) be used as a voltmeter having an adjustable range? Give reasons for the answer.

Yes. .....**(01)**

Range can be adjusted by

<u>varying the value of Q</u> **OR**

<u>increasing/varying the length of the potentiometer wire</u> .....**(01)**

(*c*) A student observed a small deflection of the galvanometer even when there is no current passing through it. Is it advisable to use this galvanometer for this experiment? Give reasons for the answer.

Yes. .....**(01)**

Zero error of the galvanometer does not affect the result of the experiment

OR

It is the deflection, not the zero reading of the galvanometer that matters in the experiment. **OR**

Experiment can be continued by observing the deflection from the initial position. **(For any correct reason)**.....**(01)**

(*d*) When the switch K_2 is open, the balance length of the potentiometer wire is l_0. When K_2 is closed, the balance length is l. Obtain an expression for the internal resistance r of the given cell in terms of l, l_0, and R.

$$\left.\begin{array}{l} E = kl_0 \\ V = kl \end{array}\right\} \quad \textbf{OR} \quad \frac{V}{E} = \frac{l}{l_0}$$ .....**(01)**

$$V = E\left(\frac{R}{R+r}\right) \quad \textbf{OR} \quad \frac{V}{E} = \frac{R}{R+r}$$ .....**(01)**

$$\therefore \frac{R}{R+r} = \frac{l}{l_0}$$

$$r = R\left(\frac{l_0}{l} - 1\right)$$ .....**(01)**

(*e*) With the given potentiometer, the balance length can be measured with a maximum error of 1 mm. If $R = 8\,\Omega$, $l_0 = 72{\cdot}4\,\text{cm}$ and $l = 50{\cdot}1\,\text{cm}$, calculate the maximum value that could be obtained for the internal resistance r.

$l_0 = 72.4 + 0.1\ \text{cm}$ **OR** $l = 50.1 - 0.1\ \text{cm}$ .....**(01)**

$r = 8 \times \left(\frac{72.4+0.1}{50.1-0.1} - 1\right) = 8 \times \left(\frac{72.5}{50.0} - 1\right)$ .....**(01)**

$= 3.55\ \Omega$ **OR** $3.60\ \Omega$ .....**(01)**

Alternative Method

$\delta r = r\left\{\frac{\delta l_0}{l_o} + \frac{\delta l}{l}\right\}$,

here $r = 8\left(\frac{72.4}{50.1} - 1\right) = 3.56$ .....**(01)**

$\delta r = 3.56\left\{\frac{0.1}{72.4} + \frac{0.1}{50.1}\right\} = 0.01\ \Omega$ .....**(01)**

$r(= 3.56 + 0.01) = 3.57\ \Omega\ \ (3.6\ \Omega)$ .....**(01)**

(*f*) Internal resistance r can be determined more accurately by a graphical method. Considering R as a variable resistor, rearrange the equation obtained in (*d*) to plot a suitable graph. Write down the independent (x) and dependent (y) variables of the graph.

$r = R\left(\frac{l_0}{l} - 1\right)$

$\frac{l_0}{l} = (r)\frac{1}{R} + 1$ **OR** $\frac{1}{l} = \left(\frac{r}{l_0}\right)\frac{1}{R} + \frac{1}{l_0}$ .....**(01)**

x: $1/R$

y: l_0/l **OR** $1/l$ .....**(01)**

(Award this mark only if the equation is correct)

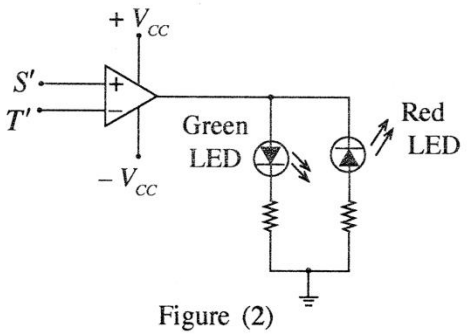

Figure (2)

(*g*) The potentiometer circuit shown in figure (1) can be modified by replacing the part of the circuit marked X in figure (1), by the circuit shown in figure (2). For this, the terminals S' and T' of the circuit shown in figure (2) are connected respectively to points S and T of the potentiometer circuit shown in figure (1).

(i) Assume that the balance point is located between A and B in the modified circuit. What is the colour of the Light Emitting Diode (LED) which is lit when the sliding key is placed at A and B?

At A: Green .....**(01)**

At B: Red .....**(01)**

(ii) Briefly explain how the balance point could be found using the modified circuit.

When the sliding key is kept at different points along the potentiometer wire, at the balance point both LEDs should not illuminate **OR**

When the sliding key is kept at different points along the potentiometer wire, at the balance point LEDs light ON and OFF, alternately. .....**(02)**

(iii) State **two** advantages of this modified circuit in finding the balance point, when compared with the circuit shown in figure (1).

- Balance point can be determined with high accuracy (due to the very high sensitivity of the circuit)
- No current passes through the points S and T even when the potentiometer is not balanced.
- Cell discharges slowly.
- Rough balancing of the potentiometer can be avoided.

(For Any two correct answers, 1 Mark for each) ……(02)

5. (*a*) In electric power generators, the frequency of the output voltage depends on the number of magnetic poles P and the number of revolutions per minute N of the generator. The frequency f in Hz is given by

$$f = \frac{P \times N}{120}.$$

A portable generator consisting of two magnetic poles typically works at 3000 revolutions per minute (rpm).

Find the following:

(i) The frequency of the output voltage of the generator

(ii) The rotational speed of the generator in radians per second (rad s^{-1}) (Take $\pi = 3$)

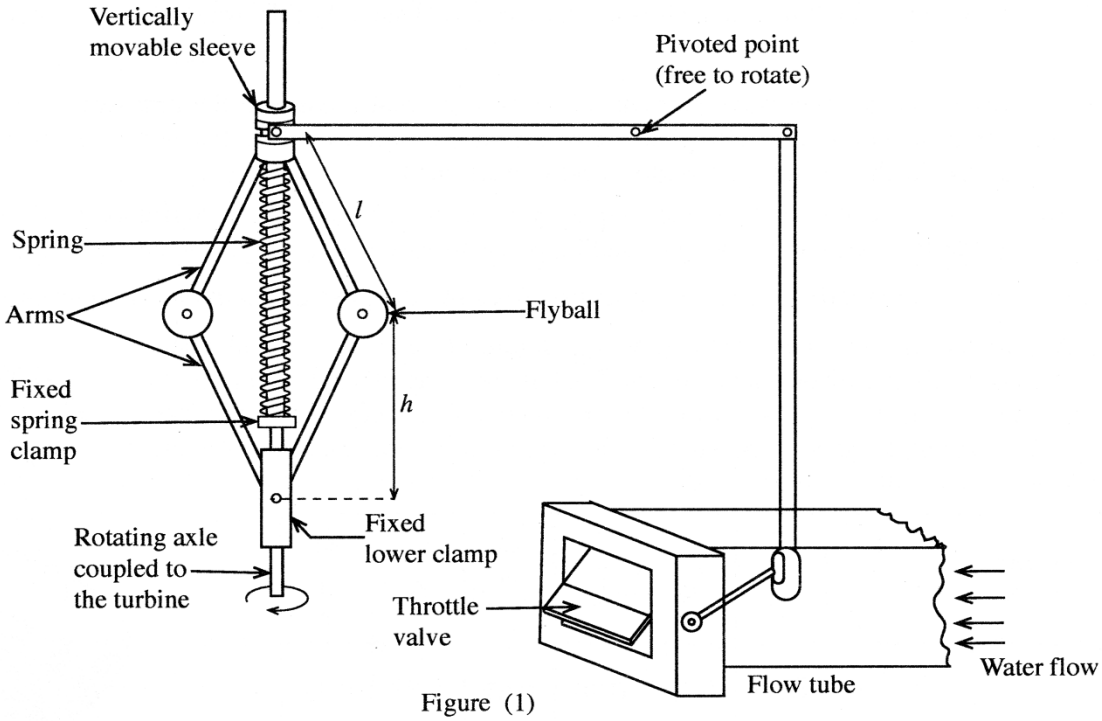

Figure (1)

(*b*) A student has designed a model of a hydro-power plant by replacing the engine of the portable generator mentioned in (*a*) above, with a turbine that can be rotated by a water flow. He observed that the frequency of the output voltage varies with the consumption of electricity even at a constant water flow. To control the frequency variation of the output, he designed a controlling device to adjust the water flow to the turbine. Schematic diagram of the controlling device connected to a throttle valve is shown in figure (1).

Assume all the joints in this device are free to move without friction. During the rotation, flyballs move horizontally and it makes the sleeve move up and down along the rotating axle. This device is symmetric about the rotating axle. Opening and closing of the throttle valve is automatically controlled by the rotational speed of the turbine. All the other parts of the device can be assumed to be massless except the flyballs.

(i) Draw the free body force diagram for a flyball assuming each arm connected to it, is under tension. Consider the mass of a flyball to be m.

(ii) If the angular velocity of each flyball about the rotational axle is ω rad s^{-1}, show that the tensions in the upper and lower arms are respectively given by $\frac{ml}{2}\left(\omega^2 + \frac{g}{h}\right)$ and $\frac{ml}{2}\left(\omega^2 - \frac{g}{h}\right)$.

Here l is the length of each arm and h is the height to each flyball from the lower clamp.

(iii) When the frequency of the output voltage is 50 Hz, the value of h is 30 cm. Show that the contribution to the tension from the term $\frac{g}{h}$ can be neglected.

(iv) If $m = 1$ kg and $l = 50$ cm, calculate the tension in an upper arm.

(v) When the frequency of the output voltage is 50 Hz, the contraction of the spring is 20 cm. Determine the spring constant of the spring.

(c)

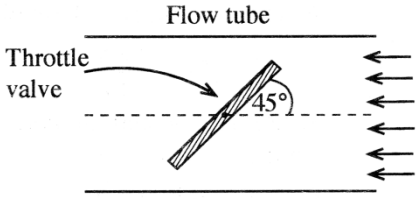

Figure (2)

When the frequency of the output voltage is 50 Hz, the throttle valve is set to block 50% of the flow. That is, the valve is making an angle of 45° with the axis of the flow tube as shown in figure (2). Assume that the closing of the throttle valve is proportional to the angle of the valve with the axis of the tube.

The frequency of the output voltage depends on the consumption of electricity. When the consumption increases, the output frequency decreases and vice versa.

(i) According to the design, when the frequency of the output voltage becomes 25 Hz, the throttle valve will be fully opened. The valve will remain fully open even for frequencies lower than 25 Hz. Determine the following at the instant of fully opening the throttle valve. (Neglect the contribution from the term $\frac{g}{h}$)

(1) Tension of an upper arm

(2) Contraction of the spring

(ii) When the frequency of the output voltage increases, the throttle valve closes gradually to decrease the flow rate. If the flow is to be blocked by 75%, what should be the frequency of the output voltage?

(a) (i) $f = \frac{3000\times 2}{120}$

$= 50$ Hz .....**(01)**

(Substitution should be there to award this mark)

(ii) Rotational speed of the generator (taking $\pi = 3$)

$\omega = 2\pi f = 2\times 3\times 50$ **OR** $\omega = \frac{3000}{60}\times 2\pi = \frac{3000}{60}\times 2\times 3$ .....**(01)**

$= 300$ rad s^{-1} .....**(01)**

(b) (i)

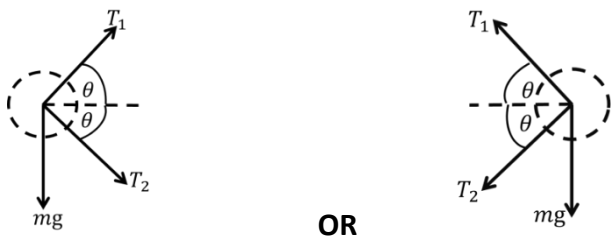

.....**(02)**

(01 Mark for *m*g being vertical and 01 Mark for tensions with any labeling. If there is a clearly identifiable difference in angles, deduct 01 mark)

(ii)

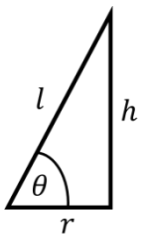

For the 1st free body force diagram (or the relevant diagram)

Applying Newton's 2nd law ($F = ma$) along → direction

$(T_1 + T_2)\cos\theta = mr\omega^2 = m\frac{v^2}{r}$ .....**(02)**

(01 Mark for LHS and 01 Mark for RHS, To award this mark, instead of r, any other symbol can be used)

Considering the forces along ↑ direction for the equilibrium of the flyball

$(T_1 - T_2)\sin\theta = mg$ .....**(01)**

Since $\sin\theta = \frac{h}{l}$ **OR** $\cos\theta = \frac{r}{l}$ .....**(01)**

where r is the distance to the centre of the flyball from the central axle.

$T_1 + T_2 = ml\omega^2$.....(1) .....**(01)**

$T_1 - T_2 = mg\frac{l}{h}$.....(2) .....**(01)**

$(1) + (2) \Rightarrow \quad T_1 = \frac{ml}{2}\left[\omega^2 + \frac{g}{h}\right]$

$(1) - (2) \Rightarrow \quad T_2 = \frac{ml}{2}\left[\omega^2 - \frac{g}{h}\right]$

(iii) When the generator operates at 50 Hz, the rotational speed

$\omega = 300 \text{ rad s}^{-1}$, and $h = 30$ cm.

$\therefore$ Therefore, $\omega^2 = (300\ )^2 = 90000 \text{ s}^{-2}$

$\frac{g}{h} = \frac{10}{30\times10^{-2}} = 33.3 \text{ s}^{-2}$ .....**(01)**

$\therefore \frac{g}{h} \ll \omega^2$ **(For the comparison of two correct values)** .....**(01)**

Therefore, the term $^{g}/_{h}$ can be neglected when determining the tensions T_1 and T_2.

(iv) Tension in an upper arm

$$T_1 = \frac{ml}{2}\left[\omega^2 + \frac{g}{h}\right] \approx \frac{ml\omega^2}{2}$$

$$= \frac{1\times50\times10^{-2}\times(300\ )^2}{2}$$ .....**(01)**

$$= 22500 \text{ N} \qquad [(2.25 - 2.50)\times10^4\text{N}]$$ .....**(01)**

(v)

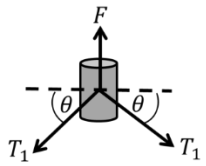

When the sleeve is in equilibrium, the spring force on the sleeve is balanced by the tensions in two upper arms as below.

When the compression of the spring (say x) is 20 cm, the spring force

$F = kx$ .....**(01)**

$= 2T_1 \sin\theta = 2T_1 \frac{h}{l}$ .....**(01)**

where k is the spring constant.

(To award this mark above free body force diagram can also be considered)

$k \times 20 \times 10^{-2} = 2 \times 22500 \times \frac{30\times10^{-2}}{50\times10^{-2}}$ .....**(01)**

$k = 1.35 \times 10^5 \text{ Nm}^{-1}$ $[(1.35 - 1.50)\times10^5 \text{ Nm}^{-1}]$ .....**(01)**

(c) **(i) (1)** When the frequency is $f = 25$ Hz, the rotational speed of the generator is $\omega = {}^{300}/_{2} = 150 \text{ rad s}^{-1}$ .....**(01)**

Tension in the upper arm

$$T_1 = \frac{ml\omega^2}{2}$$

$$= \frac{1\times50\times10^{-2}\times(150\ )^2}{2}$$ .....**(01)**

$$= 5625 \text{ N} \qquad [(5.6 - 6.2)\times10^3 \text{ N}]$$ .....**(01)**

(2) When the sleeve moves up by a distance (say d), the throttle valve opens. Then, the contraction (say e) of the spring becomes,

$e = x - d = 20 - d$ .....**(01)**

The height (h) to the flyball from the fixed lower clamp becomes,

$h = 30 + {}^{d}/_{2}$ .....**(01)**

Now for the equilibrium of the sleeve

$$F = ke = 2T_1 \sin\theta = 2T_1 \frac{h}{l}$$

$1.35 \times 10^5 \times (20 - d)\times10^{-2} = 2 \times 5625 \times \frac{(30+{}^{d}/_{2})\times10^{-2}}{50\times10^{-2}}$ **(for the substitution)**.....**(01)**

$d = 13.84$ cm (13.8 cm) .....**(01)**

Therefore, the contraction of the spring $= 20 - 13.84$ cm

$= 6.16$ cm $[6.1 - 6.2$ cm$]$ .....**(01)**

Alternative Method

When the frequency is 50 Hz,

the length of the spring $= 2h - h_o = 2 \times 30 - h_o = (60 - h_o)$ cm ....**(01)**

The natural length of the spring $= 20 + (60 - h_o) = (80 - h_o)$ cm .....**(01)**

When the frequency becomes 25 Hz, let the contraction of the spring be e(say) in cm.

Then the length of the spring $= (80 - \cancel{h_o}) - e = 2h' - \cancel{h_o}$ .....**(01)**

$$F = kx = 2T_1 \frac{h'}{l}$$

$$1.35 \times 10^5 \times e = 2 \times 5625 \times \frac{(80-e)/2}{50\times10^{-2}}$$ .....**(01)**

$$e = 6.15 \text{ cm} \qquad [6.1 - 6.2 \text{ cm}]$$ .....**(01)**

(ii) When the frequency is 50 Hz, throttle valve is 50% closed, and becomes fully open (i.e. 0% closed) when the frequency becomes 25 Hz.

Therefore, for the closing of the throttle valve changes by 50% when the frequency change is $(50 - 25)$Hz $= 25$ Hz.

.....**(01)**

Therefore, the frequency to block the throttle valve by 75% (i.e. to increase the closing by 25%) $f = 50 + \frac{25 \times 25\%}{50\%} = 50 + \frac{25}{2}$ .....**(01)**

$= 62.5$ Hz .....**(01)**

Alternative Method

When the frequency is 50 Hz, throttle valve is 50% closed, i.e. throttle valve makes an angle of 45° with the axis of the tube. When the frequency becomes 25 Hz, it becomes fully open, i.e. the throttle valve become parallel with the axis of the tube. Therefore, when the frequency is reduced by 25 Hz (from 50 Hz to 25 Hz), the change in the angle of the throttle valve with the axis of the tube is 45° .....**(01)**

To block the throttle valve by 75% , the angle should be increased by $\frac{45^o}{2} = 22.5^o$ from 45°.Therefore the frequency to block the throttle valve by 75%

$$f = 50 + \frac{25 \times 22.5^o}{45^o}$$ .....**(01)**

$= 62.5$ Hz .....**(01)**

6. (*a*) (i) Draw the standing wave patterns of the fundamental mode and the first two overtones produced by a vibrating stretched string, in **three** separate diagrams. Mark the nodes as '*N*' and the antinodes as '*A*' in the diagrams. (Neglect end corrections.)

(ii) Obtain an expression for the frequency f_n of the nth harmonic in terms of n, T, l, and m, where T is the tension, l is the length, and m is the mass per unit length of the string.

(iii) For a given string, state **two** possible ways of changing the harmonic frequencies.

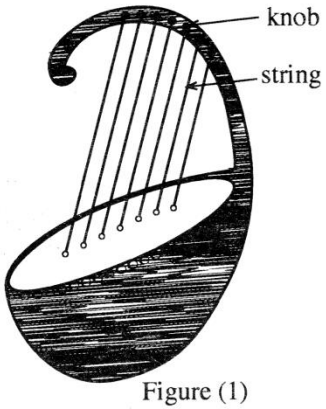

Figure (1)

(*b*) A harp like musical instrument shown in figure (1) consists of 7 identical stretched strings with different lengths. The longest string of length l_1, produces the musical note 'C' (සෙ, ஸ) with the fundamental frequency of 260 Hz. The corresponding lengths of the strings which produce all the musical notes are given in the table as fractions of l_1.

Musical Notes	සෙ C ஸ	රි D ரி	ග E க	මි F ம	ප G ப	ධ A த	නි B நி
$\frac{l}{l_1}$	1·00	0·89	0·79	0·70	0·67	0·59	0·53

(i) If all the strings are under the same tension, calculate the fundamental frequencies of musical notes 'F'(මි, ம) and 'B' (නි, நி).

(ii) To obtain a correct musical note, the frequency can be fine tuned by adjusting the tension of the string. By what percentage should the tension of the string be adjusted to change the frequency by 1%?

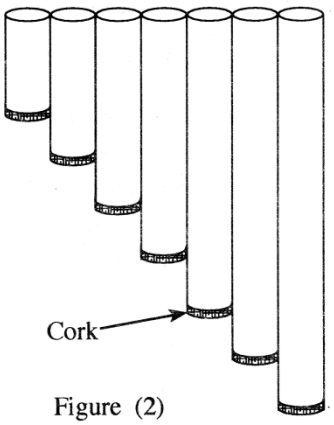

Figure (2)

(*c*) A student designs and builds a set of panpipes to produce musical notes given in the above table, by using narrow PVC pipes with different lengths as shown in figure (2). Lower end of all the pipes are closed with corks.

(i) Draw the standing wave patterns of the fundamental mode and the first two overtones produced by a one end closed pipe of length L, in **three** separate diagrams. Mark the nodes as '*N*' and the antinodes as '*A*' in the diagram. (Neglect end corrections.)

(ii) Calculate the required lengths of the pipes in cm, which produce the musical notes 'C'(සෙ, ஸ) and 'B' (නි, நி). Assume that the velocity of sound in air at room temperature is 340 m s^{-1}.

(iii) The longest pipe is found to be producing a frequency of 255 Hz instead of 260 Hz. By what distance should the cork be moved to obtain the frequency of 260 Hz.

(iv) If the cork fell completely out of a pipe, what would happen to the fundamental frequency produced by the pipe? Justify the answer with a suitable diagram.

(a) (i)

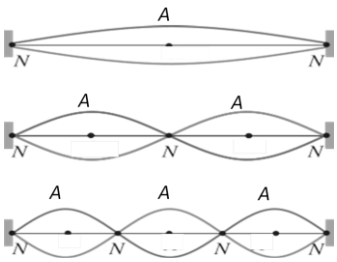

.....(01)

.....(01)

.....(01)

(Atleast one of the diagrams should have 'A' & 'N', if not deduct 01 Mark. For different lengths of the string deduct 01 Mark)

(ii) $l = n\frac{\lambda_n}{2}$ --------(A) .....(01)

$v = f_n\lambda_n$ ---------(B) .....(01)

$v = \sqrt{\frac{T}{m}}$ ---------(C) .....(01)

$\Rightarrow f_n = \sqrt{\frac{T}{m}} \Big/ \frac{2l}{n}$ .....(01)

$\Rightarrow f_n = \frac{n}{2l}\sqrt{\frac{T}{m}}$ .....(01)

(iii) Varying the (vibrating) length of the string .....(01)

Varying the tension of the string .....(01)

(No marks for only decreasing or only increasing)

(b) (i) Fundemental frequencies $n = 1,\ f_1 = \frac{1}{2l}\sqrt{\frac{T}{m}}$

Since T & m are constant, $f_1 \times l = constant$ .....(01)

$260\text{ Hz} \propto \frac{1}{l_1}$----------(X) .....(01)

Let f_2 & f_3 be the fundemental frequencies of the musical notes 'F' and 'B'.

$f_2 \propto \frac{1}{0.7l_1}$----------(Y) .....(01)

$f_3 \propto \frac{1}{0.53l_1}$----------(Z) .....(01)

(Y)/(X) $\Rightarrow \frac{f_2}{260} = \frac{1}{0.70}$

$f_2 = 371.43\text{ Hz}$ [371 - 372 Hz] .....(01)

(Z)/(X) $\Rightarrow \frac{f_3}{260} = \frac{1}{0.53}$

$f_3 = 490.57\text{ Hz}$ [490 - 491 Hz] .....(01)

(ii) $f \propto \sqrt{T}$ **OR** $f^2 \propto T$

$\Rightarrow \frac{T'}{T} = \left[\frac{1.01f}{f}\right]^2$ **OR** $\frac{T'}{T} = \left[\frac{0.99f}{f}\right]^2$ .....(01)

$\Rightarrow \frac{T'}{T} = [1.01]^2 = 1.02$, **OR** $\frac{T'}{T} = [0.99]^2 = 0.98$

$\frac{T'-T}{T}\% = 2\%$ **OR** $\frac{T-T'}{T}\% = 2\%$ .....(01)

Alternative Method

$f \propto \sqrt{T}$ **OR** $f^2 \propto T$

$\Rightarrow \frac{\Delta f}{f} = \frac{1}{2}\frac{\Delta T}{T}$ .....(01)

$\Rightarrow \frac{\Delta T}{T} = 2\frac{\Delta f}{f}$

$\frac{T'-T}{T}\% = 2\%$ .....(01)

(c) (i)

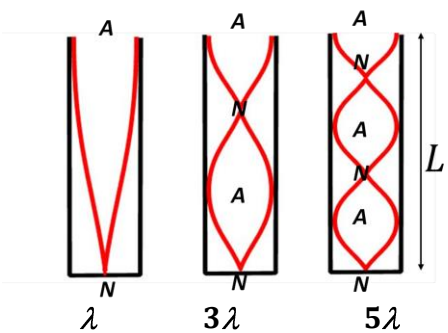

(01×3) .....(03)

(Atleast one of the diagrams should have 'A' & 'N', if not deduct 01 Mark. Deduct 1 Mark if lengths of the tubes are different)

(ii) $L = \frac{\lambda}{4}$ .....**(01)**

$L = \frac{v}{4f} = \frac{340}{4f} = \frac{85}{f}$ x 100 .....**(01)**

Required length of the pipe which produces the musical notes 'C' of frequency 260 Hz $= \frac{85}{260} \times 100$

= 32.69 cm [32.6 - 32.7 cm] .....**(01)**

Required length of the pipe which produces the musical notes 'B' of frequency 491 Hz $= \frac{85}{491} \times 100$

= 17.31 cm [17.3 – 17.4 cm] .....**(01)**

(iii) ($L \times f = constant$)

32.7 x 260 = L x 255 .....**(01)**

$L = \frac{260}{255} \times 32.7$

= 33.33 cm [33.2 – 33.4 cm] .....**(01)**

<u>0.64 cm (0.6 cm)</u> towards the open end. .....**(01)**

(iv)

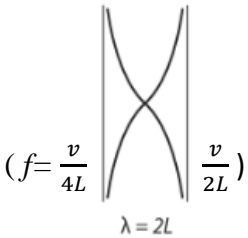

Fundamental frequency produced by the pipe will be <u>doubled/increased.</u> .....**(01)**

.....**(01)**

(For the correct diagram)

7. When an object is falling through a viscous medium, it is subjected to the buoyant force and the drag force. The buoyant force pushes the object upward while the drag force acts against the motion of the object with respect to the medium.

(*a*) The drag force for a solid spherical object falling in a liquid medium can be expressed by the Stokes' Law.

(i) Write down the Stokes' formula for a solid spherical object and name the parameters.

(ii) Write down **two** assumptions that are used in deriving the Stokes' formula.

(*b*) Consider an air bubble rising gradually upward in a viscous fluid. Stokes' Law can be applied to determine the time taken by an air bubble to reach the surface of the fluid. Neglecting the effect of the pressure change with height, the instantaneous velocity $V(t)$ of an air bubble in a viscous medium at a given time t can be given by $V(t) = V_T\left(1 - e^{-\frac{t}{\tau}}\right)$, where V_T and τ are the terminal velocity and the relaxation time of the motion of the air bubble, respectively.

(i) If the relaxation time for the motion of an air bubble in a viscous medium is 4 μs, calculate the time it takes for the instantaneous velocity to be 50% of V_T from the rest (Take $\ln 0{\cdot}5 = -0{\cdot}7$)

(ii) Calculate the time taken by the air bubble to increase the instantaneous velocity from 50% to 90% of V_T. (Take $\ln 0{\cdot}1 = -2{\cdot}3$)

(iii) Considering the answers obtained in (*b*)(i) and (*b*)(ii) above, plot the variation of the instantaneous velocity of the air bubble as a function of time. Clearly indicate V_T on the graph.

(*c*) Consider an air bubble rising from the bottom of an oil tank which is filled upto 10 m height.

(i) Obtain an expression for the resultant force acting on the air bubble in terms of η, ρ_o, ρ_a, a, and v, where η is the coefficient of viscosity of oil, ρ_o is the density of the oil, ρ_a is the density of air, a is the radius of the air bubble, and v is the velocity of the air bubble.

(ii) It is given that $\eta = 7{\cdot}5 \times 10^{-2}$ Pa s, $\rho_o = 900$ kg m^{-3}, $\rho_a = 1{\cdot}225$ kg m^{-3}, and the average radius of an air bubble $a = 0{\cdot}1$ mm. Neglecting the weight of the air bubble, and the effect due to the variation of pressure with height, calculate the terminal velocity of the air bubble.

(iii) Calculate the radius of the air bubble just below the surface of the oil, if the internal pressure of the bubble is 100·33 kPa, atmospheric pressure is 100 kPa, and the surface tension of oil is $2{\cdot}0 \times 10^{-2}$ N m^{-1}.

(iv) Considering the change in radius of the air bubble with height, sketch the variation of its instantaneous velocity with time.

(i) $F = 6\pi\eta a v$ .....**(02)**

η - Coefficient of viscosity
a - Radius of the sphere
v - Velocity of the sphere
} $(\mathbf{01} \times \mathbf{3})$.....**(03)**

(ii) Flow is streamline with respect to the object
Surface of the object is smooth
No interaction with other objects/ Infinite large area around the object.
The temperature of the fluid is constant
Made of homogeneous material
Fluid must be at rest **(For any two assumptions with 01 Mark each)**.....**(02)**

(a) **(i)** $V(t) = V_T\left(1 - e^{-t/\tau}\right)$

$50\ \%\ V_T = V_T\left(1 - e^{-t/\tau}\right) \Rightarrow 1 - e^{-t/\tau} = 0.5$ .....**(01)**

$\Rightarrow e^{-t/\tau} = 0.5 \Rightarrow -t/\tau = \ln 0.5 = -0.7$ .....**(01)**

$t = 0.7 \times \tau = 0.7 \times 4 \times 10^{-6} = 2.8 \times 10^{-6}$ s .....**(No marks allocated)**

(ii) $90\ \%\ V_T = V_T\left(1 - e^{-t/\tau}\right) \quad \Rightarrow 1 - e^{-t/\tau} = 0.9$ ……..**(01)**

$e^{-t/\tau} = 0.1 \ \Rightarrow -t/\tau = \ln 0.1 = -2.3$ ……..**(01)**

$t = 2.3 \times \tau = 2.3 \times 4 \times 10^{-6}\ \text{s} = 9.2 \times 10^{-6}\ \text{s}$ ……..**(No marks allocated)**

(iii)

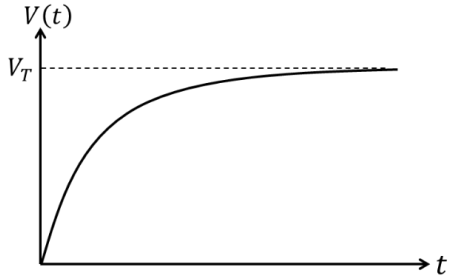

……..**(03)**

(01 Marks for the shape of the graph, and 01 Mark for marking the axis, 01 mark for indicating V_T)

(b) **(i)** Forces acting on the air bubble are buoyant force (up thrust) ↑, drag force ↓, and weight of the air bubble ↓.

The resulting force on the air bubble along ↑ direction

$F_R = V\rho_o g - 6\pi\eta a v - V\rho_a g$ ……..**(03)**

(For each correct term with correct sign: 01 Mark)

$= \frac{4}{3}\pi a^3\rho_o g - 6\pi\eta a v - \frac{4}{3}\pi a^3\rho_a g$ ……..**(01)**

(ii) When the terminal velocity is achieved, $F_R = 0$ ……..**(01)**

Neglecting the weight (i.e. $\frac{4}{3}\pi a^3\rho_a g$) of the air bubble and the effect due to the variation of pressure with height (i.e. no change in volume)

$6\pi\eta a v_T = \frac{4}{3}\pi a^3\rho_o g \ \Rightarrow \quad v_T = \frac{2}{9}\frac{\rho_o g}{\eta}a^2$ ……..**(02)**

$v_T = \frac{2}{9} \times \frac{(900)\times 10}{7.5\times 10^{-2}} \times (0.1 \times 10^{-3})^2$ ……..**(01)**

$= 2.67 \times 10^{-4}\ \text{m s}^{-1} \quad [(2.6 - 2.7) \times 10^{-4}\ \text{m s}^{-1}]$ ……..**(01)**

(iii) The difference in pressure of the air bubble inside and outside

$\Delta P = P_{\text{inside}} - P_{\text{outside}} = 2T/r$ ……..**(02)**

(01 Mark each for each side of the equation)

$(100.33 - 100) \times 10^3 = 2 \times (2 \times 10^{-2})/r$ ……..**(01)**

$r = 1.21 \times 10^{-4}\ \text{m} \quad [1.2 \times 10^{-4}\ \text{m}]$ …….. **(01)**

(iv)

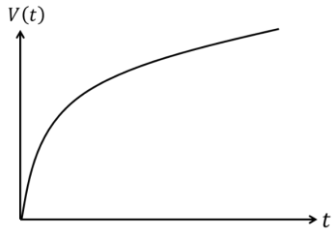

The terminal speed $v_T \propto a^2$, therefore v_T increases as the radius of the air bubble a increases. But due to the pressure variation with height, the volume of the air bubble increases and therefore a increases. Due to this continuous variation of a, the air bubble accelerates without achieving the terminal speed.

……..**(03)**

(1 mark for axis labeling, 1 mark for behavior of initial rising, and the 1 mark is for later, continuous slow rise)

8. (*a*) (i) A current I flows through a thin wire of very small length Δl. Show that the magnetic flux density ΔB at a point with a perpendicular distance d away from this wire, is given by $\frac{\mu_0 I \Delta l}{4\pi d^2}$.

(ii)

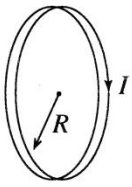

Figure (1)

A current I flows through a flat circular coil of radius R with N number of turns as shown in figure (1). Obtain an expression for the magnitude of the magnetic flux density B at the centre of the coil.

(iii)

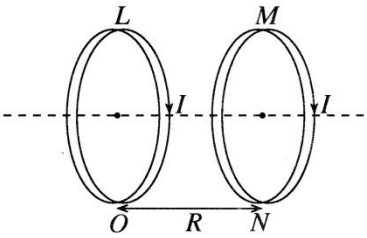

Figure 2(a)

Two such coils are placed coaxially with a separation R as shown in figure 2(a). The current I flows through both coils in the same direction. Figure 2(b) shows the vertical cross section of the coils through the common axis.

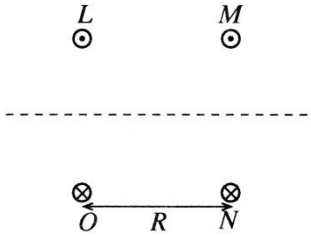

Figure 2(b)

Copy the figure 2(b) onto the answer script and draw the magnetic field lines to illustrate the magnetic field due to both coils.

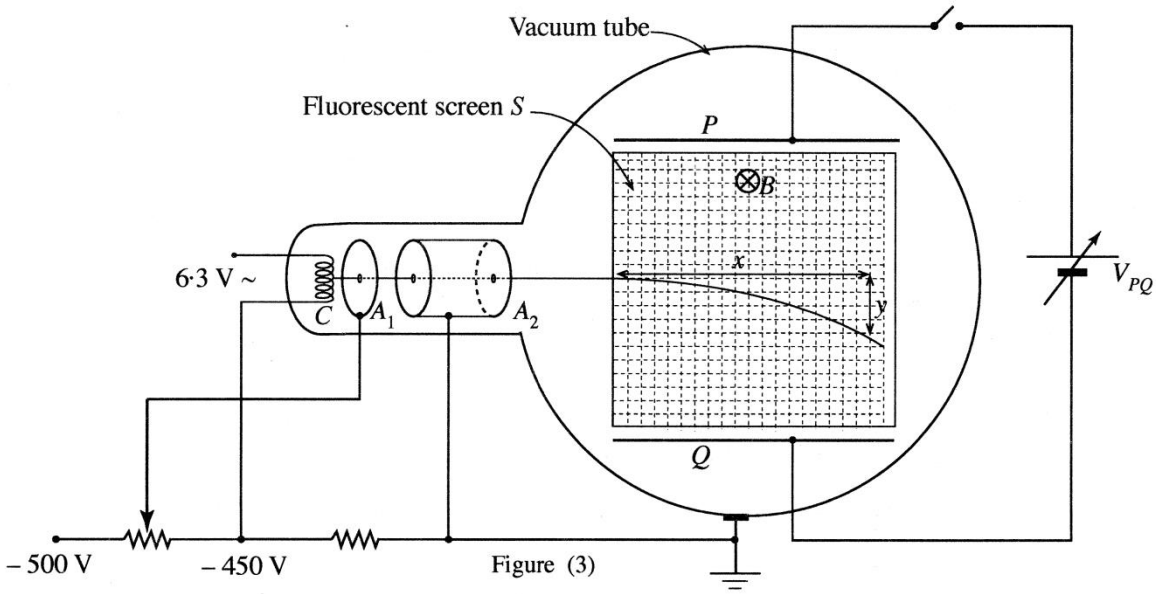

Figure (3)

(*b*) The apparatus shown in figure (3) can be used to determine the charge to mass ratio $\left(\frac{e}{m_e}\right)$ of an electron. The vacuum tube has a filament cathode C, electrodes A_1 and A_2, and a vertical fluorescent screen S with grid lines. The path of the electron beam can be seen on the fluorescent screen.

(i) The function of the electrode A_1 is to control the intensity of the electron beam. What is the function of the electrode A_2?

(ii) If a negative voltage ($-V$) is applied to electrode A_1, obtain an expression for the speed of an electron travelling through the electrode A_2. (Charge of an electron is $-e$ and mass of an electron is m_e.)

(iii)

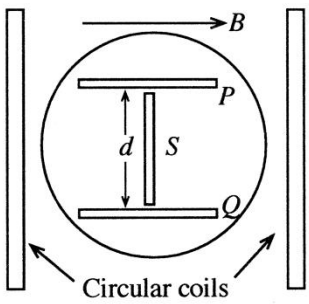

Figure (4)

The spherical part of the tube is placed between two flat circular coils carrying the same current as shown in figure (4). Thereby a uniform magnetic field B is applied perpendicularly to the screen S. This makes the electrons move in a circular path.

If the radius of the path of the electron beam is r, obtain an expression for the ratio $\left(\frac{e}{m_e}\right)$ of the electron.

(*c*) A dc voltage can be applied between two parallel metal plates P and Q as shown in figure (3). The plates P and Q are separated by a distance d as shown in figure (4). While the magnetic field B is applied, the potential difference between the plates V_{PQ} can be adjusted until there is no deflection of the electron beam. This process can be utilized as an alternative way to determine the speed of the electrons.

(i) Draw the electric and magnetic forces acting on an electron within the plates P and Q, after the above adjustment is done.

(ii) Obtain an expression for the speed of the electrons in terms of d, B and V_{PQ}.

(iii) When B = 1 mT and V_{PQ} = 0, the radius of the path of the electrons is 6 cm. When V_{PQ} = 840 V, there is no deflection of the electron beam. The separation between the plates P and Q is 8 cm.
Calculate
(1) the speed of an electron, and
(2) the charge to mass ratio $\left(\frac{e}{m_e}\right)$ of an electron.

(a) (i) From Biot-Savart Law $\Delta B = \frac{\mu_0 I \Delta l}{4\pi d^2}\sin\theta$ .....**(01)**

$\Delta B = \frac{\mu_0 I \Delta l}{4\pi d^2}\sin\left(\frac{\pi}{2}\right)$ .....**(01)**

$$\Delta B = \frac{\mu_0 I \Delta l}{4\pi d^2}$$

(ii)

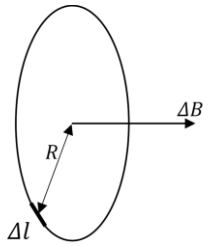

Magnetic flux density at the centre of the coil due to Δl,

$$\Delta B = \frac{\mu_0 I \Delta l}{4\pi R^2}$$ .....**(01)**

Magnetic flux density at the centre due to whole coil, $B = \sum \Delta B$

$B = \sum \frac{\mu_o}{4\pi}\frac{I\Delta l}{R^2}$ **OR** $B = \frac{\mu_o}{4\pi}\frac{I}{R^2}\sum \Delta l$

OR

$B = \frac{\mu_0 I}{4\pi R^2}(\Delta l_1 + \Delta l_2 + \Delta l_3 + \cdots\cdots\cdots \Delta l_n)$ .....**(01)**

$B = \frac{\mu_o}{4\pi}\frac{I}{R^2}(2\pi RN)$ .....**(02)**

(1 Mark for $2\pi R$ and 1 Mark for multiplying by N)

$B = \frac{\mu_o I N}{2R}$ .....**(01)**

(iii)

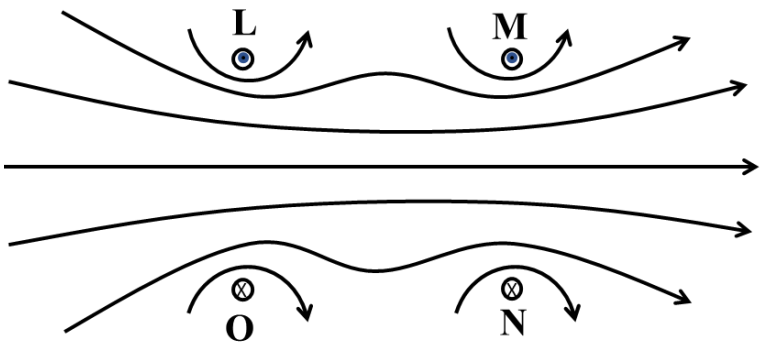

At least 2 nearly parallel lines close to the centre of the coils .....**(01)**
Arrow/s in a central line/s of force in correct direction .....**(01)**
Additional symmetric lines with arrow/s of force on the same coil .....**(01)**

(b)(i) Accelerating electrons (towards A_2) **OR** Producing a collimated beam of high velocity electrons .....**(02)**

(ii) Kinetic Energy + Potential Energy at A_1 = K.E. + P.E. at A_2

OR

Considering the conservation of energy **OR** For a**ny correct reasoning** ….**(01)**

$$0 + (-e)(-V) = \frac{1}{2}m_e v^2 + 0$$ ……**(02)**

(1 Mark each for writing each side of the equation)

$$v^2 = \frac{2eV}{m_e}$$

$$v = \sqrt{\frac{2eV}{m_e}}$$ ……**(01)**

Alternative Method

If the distance between the two anodes is l, and the electric field between the two anodes is E, the force on an electron $F_e = eE$

$$m_e a = e\left(\frac{V}{l}\right)$$ ……**(01)**

$$\therefore a = \frac{eV}{lm_e}$$ ……**(01)**

Using $v^2 = u^2 + 2as$

$$v^2 = 0 + 2\left(\frac{eV}{lm_e}\right)l$$ ……**(01)**

$$v = \sqrt{\frac{2eV}{m_e}}$$ ……**(01)**

(iii) For circular motion of an electron;

Centripetal force = force on an electron due to magnetic field

$$\frac{m_e v^2}{r} = Bev$$ ……**(02)**

(1 Mark each for each side of the equation)

$$v = \frac{Ber}{m_e}$$

$$\therefore \frac{Ber}{m_e} = \sqrt{\frac{2eV}{m_e}} \quad \textbf{OR} \quad \left(\frac{Ber}{m_e}\right)^2 = \frac{2eV}{m_e}$$ ……**(01)**

$$\frac{e}{m_e} = \frac{2V}{B^2r^2}$$ ……**(01)**

(c) (i)

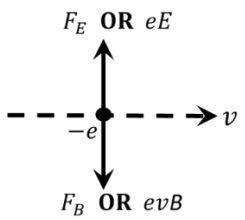

……**(01)**

……**(01)**

(*E* is the Electric Field Intensity between the plates, P and Q)

(ii) For no deflection of electrons; $F_B = F_E$

$$Bev = eE$$ ……**(01)**

$$Bev = e\left(\frac{V_{PQ}}{d}\right)$$ ……**(01)**

$$v = \frac{V_{PQ}}{Bd}$$ ……**(01)**

(iii) (1) $v = \frac{V_{PQ}}{Bd}$

$= \frac{840}{(1\times10^{-3})\times(8\times10^{-2})}$ .....**(01)**

$v = 1.05 \times 10^{7}\ \text{m s}^{-1}$ .....**(01)**

(2) For circular motion of an electron

$Bev = \frac{m_e v^2}{r}$

$\frac{e}{m_e} = \frac{v}{Br}$ .....**(01)**

$= \frac{1.05\times10^{7}}{(1\times10^{-3})\times(6\times10^{-2})}$ .....**(01)**

$= 1.75 \times 10^{11}\ \text{C kg}^{-1}$ .....**(01)**

9. Answer either part (A) or part (B) only.

Part (A)

(*a*) The electromotive force (emf) of an electric source is defined as the work done by the source on a unit charge. Using this definition;

(i) determine the units of emf.

(ii) obtain an expression for the power generated by a source in terms of its emf E and the current I flowing through it.

(*b*) A source of emf E and internal resistance r is connected to an external resistor with resistance R. Obtain an expression for the total energy dissipated in the circuit in time t, in terms of E, r, R, and t.

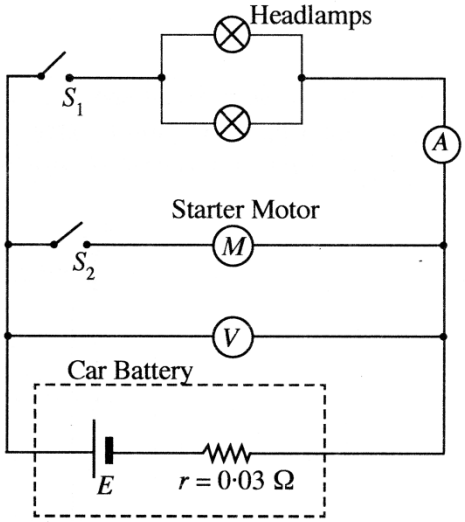

Figure (1)

(*c*) Consider an electrochemical battery of a car that powers the starter motor and the headlamps as shown in the circuit of figure (1). Rated power of each headlamp is 60 W. The internal resistance of the battery is 0·03 Ω. Consider that the ammeter behaves as an ideal ammeter.

When only the headlamps are turned on (S_1 is closed) without starting the car (S_2 is open), the voltmeter shows a value of 12·0 V.

(i) What is the reading of the ammeter?

(ii) What is the resistance of a headlamp?

(iii) Calculate the emf of the battery.

(*d*) When the starter motor is just turned on (S_2 is just closed) while the headlamps are ON, the ammeter shows a value of 8·0 A. Calculate,

(i) the current through the starter motor, and

(ii) the resistance of the starter motor.

(*e*) When the armature of the starter motor is rotating while the headlamps are ON, the current through the starter motor is 34·2 A and the voltmeter reading is 11·0 V.

Calculate,

(i) the back emf, and

(ii) the efficiency of the starter motor, at this instant.

(*f*) Sketch the variation of the back emf E_b of the motor with the current flowing through it.

(*g*) The battery discharged considerably because the driver parked the car without turning off the headlamps on a certain night. As a result, emf of the battery dropped to 10·8 V and its internal resistance increased to 0·24 Ω. The current through the starter motor was not sufficient to rotate it due to the discharge of the battery. Find the current through the starter motor at this instance.

(*h*) In the situation mentioned in (*g*) above, the driver used an external battery with an emf 12·3 V and an internal resistance 0·02 Ω to jump start the car. For this, the external battery was connected to the discharged battery using two jumper cables, each having a resistance of 0·015 Ω and the car was then started.

(i) Draw the circuit diagram showing the connections to the external battery with the discharged battery, when jump starting the car.

(ii) Calculate the **maximum** current through the starter motor when starting the engine.

9. (Part A)

a) Electromotive Force (EMF) = Work Done/Charge

(i) $E = \frac{W}{q}$

Units $\quad J\,C^{-1}$ .....**(02)**

(ii) Work done $\quad W = Eq$ .....**(01)**

Power generated by the source

$P = \frac{W}{t} = E\frac{q}{t}$ .....**(01)**

$P = EI$ .....**(01)**

(The given definition must be used to award marks)

b)

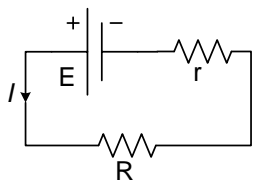

Total energy dissipated in the circuit in time $t \quad = EIt$ .....**(01)**

$E = I(R + r)$ **OR** $I = \frac{E}{R+r}$ .....**(01)**

∴ Total energy dissipated in the circuit in time t is $E\left(\frac{E}{R+r}\right)t = \frac{E^2}{(R+r)}t$.....**(01)**

Alternative Method

Total energy dissipated in the circuit in time $t \; = I^2(R + r)t$ .....**(01)**

$E = I(R + r) \;\Rightarrow I = \frac{E}{R+r}$ .....**(01)**

∴ Total energy dissipated in the circuit in time t is

$\left(\frac{E}{R+r}\right)^2 (R + r)t = \frac{E^2}{(R+r)}t$ .....**(01)**

(c)(i) Apply $P = VI$ for a headlamp

$60 \; = 12 \; \times I$ **OR** $I = 5\,A$ .....**(01)**

Reading of the ammeter $= 2I = 10$ A .....**(02)**

(ii) To find the resistance of a headlamp use one of the equations below

$P = I^2R$ **OR** $P = \frac{V^2}{R}$ **OR** $V = IR$

$P = I^2R$ **OR** $60 = 25R$ .....**(01)**

$R = 2.4\,\Omega$ .....**(01)**

(iii) For battery

$E = V + Ir = 12 + (10 \times 0.03)$ .....**(01)**

$= 12.3\,V$ .....**(01)**

(d)

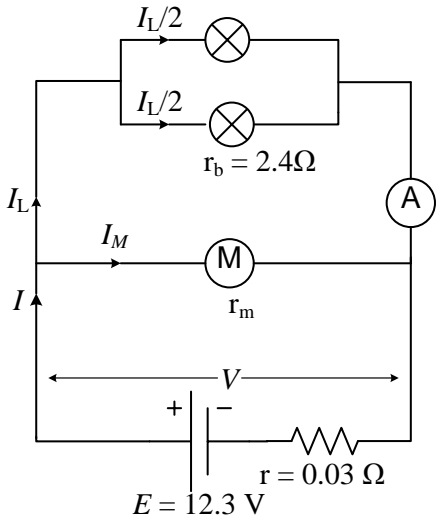

$I_L = 8\ A$

(i) $I = I_L + I_M \rightarrow (1)$

$V = E - Ir \rightarrow (2)$

$V = \frac{I_L}{2} r_b \rightarrow (3)$

$(3) => V = 4 \times 2.4 = 9.6\ V$ .....**(01)**

$(2) => I = \frac{12.3-9.6}{0.03} = 90\ A$ .....**(01)**

$(1) => I_M = 90 - 8 = 82\ A$ .....**(01)**

(ii) $V = I_M r_m => r_m = \frac{9.6}{82}$ .....**(01)**

$= 0.117\ \Omega = 0.12\ \Omega$ .....**(01)**

(e) **(i)** $V' = 11.0\ V,\ \ I_M' = 34.2\ A$

$V' = E_{back} + I_M' r_m$ **OR** $E_{back} = 11 - 34.2 \times 0.12 = 6.90\ V$....(**No marks allocated**)

(ii) Efficiency of the stater motor $= \frac{\text{Useful output power}}{\text{Input Power}} \times 100\ \%$

$\eta = \frac{E_{back} \times I_M'}{V' \times I_M'} \times 100 = \frac{6.896}{11} \times 100 = 62.7\%$ .....(**No marks allocated**)

(f)

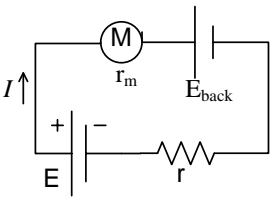

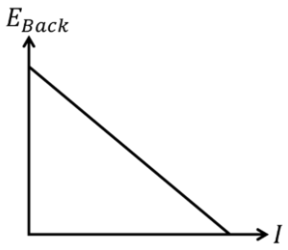

.....**(01)**

(For the shape with correct axis only)

(g)

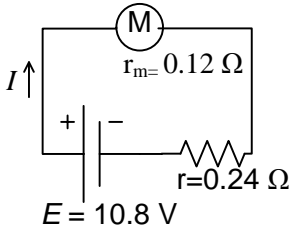

<u>Case I:</u> Head lamps are OFF.

$10.8 = (0.24 + 0.12)\ I$ .....**(01)**

(For the correct substitution)

$I = 30$ A **OR** 30.25 A .....**(01)**

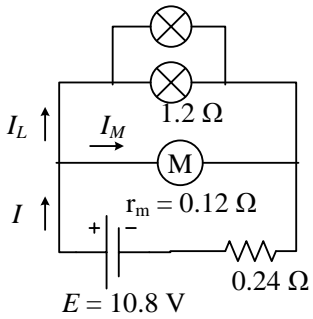

Case II: The headlamps are kept ON

$10.8 - (I_L + I_M)0.24 = I_M 0.12$

$10.8 - (I_L + I_M)0.24 = I_L 1.2$ **(For any correct equation)……..(01)**

Solving above two equations $I_M = 28.12$ A **OR** 28.35 A……**(01)**

(h) (i)

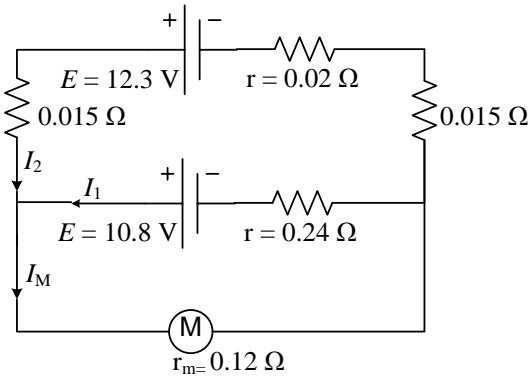

……**(02)**

(Positive terminal of discharged battery to positive terminal of external battery should be connected.)

(ii) $I_M = I_1 + I_2 \rightarrow (1)$ ……**(01)**

$10.8 = 0.12(I_1 + I_2) + 0.24 I_1$

$36 I_1 + 12 I_2 = 1080 \rightarrow (2)$ ……**(01)**

$12.3 = 0.12(I_1 + I_2) + 0.02 I_2 + 0.03 I_2$

$12 I_1 + 17 I_2 = 1230 \rightarrow (3)$ ……**(01)**

$(3) \times 3 - (2) => 39 I_2 = 2610$

$I_2 = \frac{2610}{39} = 66.9 \approx 67$ A **OR** 68 A ……**(01)**

$(2) => I_1 = \frac{1080 - 12 \times (67)}{36} = 7.66 \approx 8.0$ A

$(1) => 67 + 8 \approx 75$ A **OR** 76 A ……**(01)**

Part (B)

(*a*) (i) Why Field Effect Transistors (FET) are called unipolar devices? What are the charge carriers contributing to the operation of FETs?

(ii) State why FETs are also known as voltage-controlled devices.

(iii)

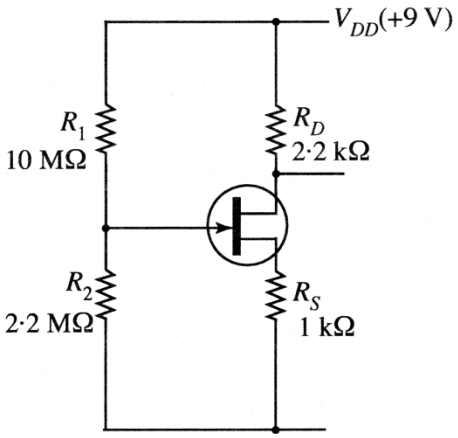

Figure (1)

Calculate the drain current I_D and the Gate-Source voltage V_{GS} for the circuit shown in figure (1), assuming $V_D = 5$ V.

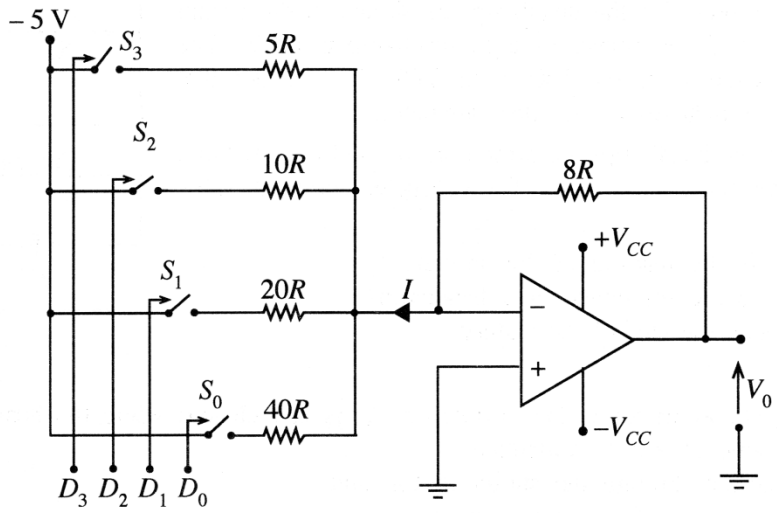

Figure (2)

(*b*) In the Op–amp circuit shown in figure (2), each electromechanical switch S_i (i = 0, 1, 2, 3) is operated by applying an electrical signal D_i (i = 0, 1, 2, 3) which can be 'High' (5 V) or 'Low' (0 V). When D_i is 'High' the respective switch S_i will be closed and otherwise, it will be open.

(i) When D_2 is 'High', find the current through the resistor 10R in terms of R.

(ii) If a set of voltages (5 V, 0 V, 5 V, 5 V) is applied simultaneously to operate the switches S_3, S_2, S_1, S_0, respectively, calculate the current I indicated in figure (2) in terms of R.

(iii) Calculate the output voltage V_0 when a set of voltages (5 V, 5 V, 5 V, 5 V) is applied simultaneously to operate the switches S_3, S_2, S_1, S_0, respectively.

(*c*) A cash operated snack dispenser will provide a pack of '*Marie*' or '*Chocolate Cream*' biscuits und the following conditions.

- The correct amount of cash is inserted (*I*)
- '*Marie*' (*M*) or '*Chocolate Cream*' (*C*) is selected
- If '*Marie*' is selected, 'Availability of *Marie*' in the dispenser (*X*)
- If '*Chocolate Cream*' is selected, 'Availability of *Chocolate Cream*' in the dispenser (*Y*)

(i) Obtain the logic expression for the conditions under which a pack of biscuits may be obtained.

(ii) Show how this may be implemented using logic gates.

09.(Part B)

(a) (i) Because they <u>operate only</u> with <u>one type of charge carriers</u> ……**(01)**

Type of charge carriers <u>either electrons or holes</u> ……**(01)**

(No Marks for electrons and holes)

(ii) <u>Voltage between two of the terminals (Gate and Source) controls the current through the device</u> ……**(01)**

(iii) Voltage drop accross the drain resistor R_D

$V_{DD} - V_D = I_D R_D \quad \Rightarrow \quad I_D = \frac{V_{DD}-V_D}{R_D} = \frac{9-5}{2{\cdot}2\times10^3}$ ……**(01)**

$I_D = 1.82$ mA [1.81 – 1.82 mA] ……**(01)**

Voltage at source terminal

$V_S = I_D R_S = (1.82 \times 10^{-3}) \times 1\times10^3 = 1{\cdot}82$ V [1.81 – 1.82 V] ……**(01)**

Voltage at gate terminal using potential divider made by R_1 and R_2

$V_G = \left(\frac{R_2}{R_1+R_2}\right) V_{DD} = \frac{2{\cdot}2\times10^6}{12{\cdot}2\times10^6} \times 9 = 1{\cdot}62$ V ……**(01)**

The Gate-Source Voltage; $V_{GS} = V_G - V_S = 1{\cdot}62 - 1{\cdot}82$ ……**(01)**

$= -0{\cdot}2$ V [(-0.19 V) – (-0.20 V)] ……**(01)**

(b) (i)

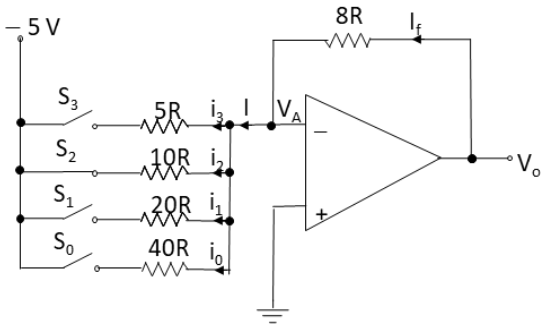

According to the conditions for ideal OP-AMP (from the golden rules of OP-AMP) $\Rightarrow$ $V_A = V_- = V_+ = 0$ (Since non-inverting terminal is grounded)

i.e. point A is at virtual ground

$\therefore i_2 = \frac{V_A-(-5)}{10R} = \frac{0-(-5)}{10R}$ ……**(01)**

$= \frac{1}{2R}$ ……**(01)**

(iii) According to the conditions for ideal OP-AMP, the current following in to the OP-AMP through the inverting terminal is zero.

By applying Kirchoff's current law to the node at the inverting terminal of OP-AMP

$I = i_3 + i_2 + i_1 + i_0$ ……**(01)**

$= \frac{0-(-5)}{5R} + \frac{0}{10R} + \frac{0-(-5)}{20R} + \frac{0-(-5)}{40R}$ ……**(01)**

$= \frac{1}{R} + 0 + \frac{1}{4R} + \frac{1}{8R}$

$= \frac{11}{8R}$ ……**(01)**

<u>Alternative Method</u>

Finding equivalent resistance

$\frac{1}{R'} = \frac{1}{5R} + \frac{1}{20R} + \frac{1}{40R}$ ……**(01)**

$\frac{1}{R'} = \frac{11}{40R}$ ……**(01)**

$I = \frac{0-(-5)}{40R/11} = \frac{11}{8R}$ ……**(01)**

iii) All the switches are closed (as in the same way of part ii)

$$I = i_3 + i_2 + i_1 + i_0$$
$$I = \frac{5}{5R} + \frac{5}{10R} + \frac{5}{20R} + \frac{5}{40R}$$
$$I = \frac{1}{R} + \frac{1}{2R} + \frac{1}{4R} + \frac{1}{8R}$$

Since the current following into the OP AMP through the inverting terminal is zero

Also $I_f = I$ .....**(01)**

$I_f = \frac{V_o - V_A}{8R}$ .....**(01)**

$= \frac{V_o - 0}{8R}$ .....**(01)**

$\therefore \frac{V_o}{8R} = \frac{15}{8R}$ .....**(01)**

$V_o = 15$ V .....**(01)**

Alternative method

Since all switches are closed, equivalent resistance of the input side

$\frac{1}{R'} = \frac{1}{5R} + \frac{1}{10R} + \frac{1}{20R} + \frac{1}{40R}$ .....**(01)**

$\frac{1}{R'} = \frac{15}{40R}$

$\therefore R' = \frac{40R}{15}$ .....**(01)**

Voltage gain of an inverting amplifier $= \frac{V_o}{V_{in}} = -\frac{R_f}{R_{in}}$ .....**(01)**

$\therefore V_o = -\frac{8R \times 15}{40R} \times -5$ .....**(01)**

$V_o = 15$ V .....**(01)**

(c) (i) B = I [(MX) + (CY)] .....**(04)**

(01 mark each for correct I, MX, CY and + terms)

Alternative Method 1

B = IMX + ICY .....**(04)**

(01 mark each for correct IMX and ICY terms, and 02 marks for "+" term)

Alternative Method 2

I	M	C	X	Y	B
1	0	1	0	0	0
1	0	1	0	1	1
1	0	1	1	0	0
1	0	1	1	1	1
1	1	0	0	0	0
1	1	0	0	1	0
1	1	0	1	0	1
1	1	0	1	1	1

.....**(02)**

(Award for 4 rows with $B = 1$, 1 mark each for 2 correct rows)

$B = I\bar{M}C\bar{X}Y + I\bar{M}CXY + IM\bar{C}X\bar{Y} + IM\bar{C}XY$ .....**(02)**

(ii)

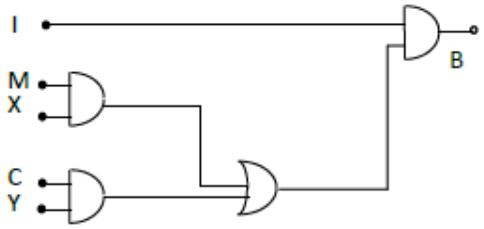

……(07)

(02 marks each for 1st two AND gates with correct inputs, 02 marks for OR gate with correct inputs, 01 mark for final AND gate with correct "I" input)

Alternative Method 1

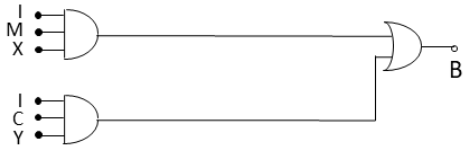

……(07)

(03 marks each for the two AND gates with correct inputs, 01 mark for final OR gate with correct inputs)

Alternative Method 2

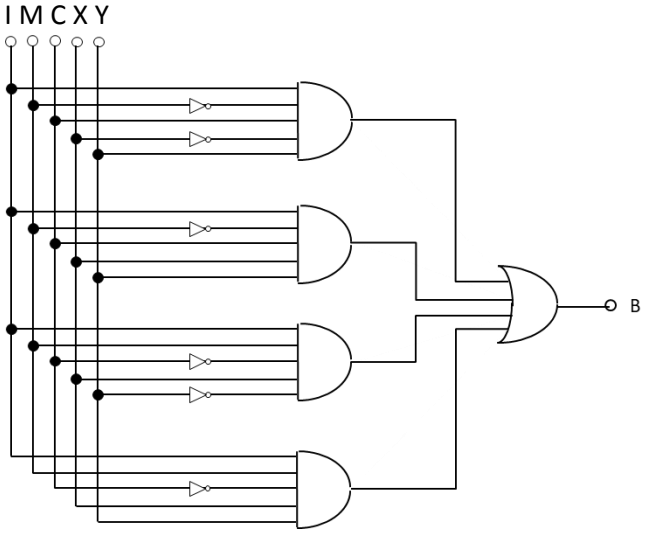

……(07)

(02 marks for the first AND gate, 01 mark each for remaining three AND gates with correct inputs, 02 marks for final OR gate with correct inputs)

10. Answer either part (A) or part (B) only.

Part (A)

(*a*) (i) State the Boyle's law and the Charles' law.

(ii) Derive the ideal gas equation using the above laws.

(*b*) A deflated tyre of volume V and initial pressure P_0, at room temperature T_R is connected to a compressed nitrogen (N_2) gas tank via a valve. The tyre initially contains only N_2 gas. After inflating the tyre with N_2 gas, its final pressure is P and it contains a total of n number of N_2 moles. Assume that there is no change in volume of the tyre.

(i) Assuming that the N_2 gas inside the tyre behaves like an ideal gas, show that the number of moles of N_2 gas pumped into the tyre is $n\left(1-\frac{P_0}{P}\right)$.

(ii) Obtain an expression for the work done to inflate the tyre with N_2 gas.

(iii) Assuming that the pumping process of N_2 gas is adiabatic, show that the change in the temperature of the N_2 gas inside the tyre is $\frac{2}{5}\left(1-\frac{P_0}{P}\right)T_R$. The change in internal energy of an ideal gas is given by $\Delta U = n\, C_V\, \Delta T$, where C_V is the molar heat capacity at constant volume and ΔT is the change in temperature. The molar heat capacity at constant volume of a diatomic ideal gas is $\frac{5R}{2}$, where R is the universal gas constant.

(iv) This change in temperature, increases the pressure temporarily to a higher value. Show that this change in pressure is $\frac{2}{5}\left(P-P_0\right)$.

(*c*) Gauge pressure is the pressure measured relative to atmospheric pressure. Gauge pressure of a tyre is usually expressed in psi (pound per square inch) units. (1 atm $\simeq$ 100 kPa and 1 psi $\simeq$ 7 kPa)

A deflated tyre at 20 psi pressure is pumped further with N_2 gas to a pressure of 30 psi at room temperature (27° C).

(i) Calculate the change in temperature of N_2 gas in the tyre.

(ii) Calculate the maximum pressure in the tyre due to this change in temperature.

(iii) Usually this temporary increase in pressure is not observable when pumping N_2 gas further to a deflated tyre. Give **two** possible reasons for not observing the increase in pressure.

10. Part (A)

(a) (i) <u>Boyle's law</u>

The pressure of a given mass of a gas is inversely proportional to its Volume provided that the temperature remains constant

OR

$P \propto \frac{1}{V}$ for a given mass of the gas at constant temperature, where V & P are volume and pressure of the gas, respectively.

OR

$PV = constant$ for a given mass of the gas at constant temperature, where V & P are volume and pressure of the gas, respectively. .....**(02)**

<u>Charles' law</u>

The volume of a given mass of the gas is directly proportional to its absolute temperature, provided that the pressure remains constant.

OR

$V \propto T$ for a given mass of the gas under a constant pressure, where V & T are volume and absolute temperature of the gas, respectively.

OR

$\frac{V}{T}$ = constant for a given mass of the gas under a constant pressure, where V & T are volume and absolute temperature of the gas, respectively. .....**(02)**

(ii)

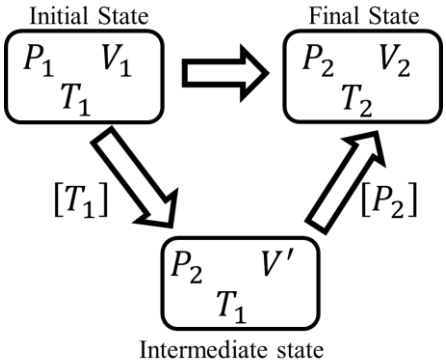

Consider one mole of a gas going through the following two stage processes with the initial and final values of the volume, pressure and absolute temperature are (V_1, P_1, T_1) and (V_2, P_2, T_2), respectively.

Applying Boyle's law for the constant temperature process

$P_1V_1 = P_2V'$ ----------(A) .....**(01)**

Applying Charles' law for the constant pressure process

$\frac{V'}{T_1} = \frac{V_2}{T_2}$ ----------(B) .....**(01)**

(A) & (B) $\Rightarrow$ $\frac{P_1V_1}{T_1} = \frac{P_2V_2}{T_2}$ $\Rightarrow \frac{PV}{T}$ = constant, ...**(01)**

For one mole of gas, the constant is known as the universal gas constant R.

$\frac{PV}{T} = R$ for one mole of gas. .....**(01)**

If there are n mole of gas, $\frac{PV}{T} = nR$ .....**(01)**

$$PV = nRT$$

(b) (i) Let n_0 be the number of moles of the air in the type at pressure P_0 at T_R

$n_0 = \frac{P_0V}{RT_R}$ .....**(02)**

$n = \frac{PV}{RT_R}$ .....**(02)**

Number of moles of the air from the tank to the tyre

$n' = n - n_0 = \frac{PV}{RT_R} - \frac{P_0V}{RT_R}$ .....**(01)**

$= \frac{V(P-P_0)}{RT_R}$

$= n\left(\frac{P-P_0}{P}\right)$ .....**(01)**

$= n\left(1 - \frac{P_0}{P}\right)$

(ii) Let V' be the volume of these n' moles of air in the tank under pressure P_C at temperature T_R

$V' = \frac{n'RT_R}{P_C} = \left(1 - \frac{P_0}{P}\right)\frac{nRT_R}{P_C}$

As N_2 gas flows from the tank into the tyre through the valve, the tank does work at constant pressure P_C given $= P_CV'$ .....**(01)**

(Award this mark for identifying the work as $P\,\Delta V$)

$= nRT_R\left(1 - \frac{P_0}{P}\right)$ .....**(No marks allocated)**

(iii) $\Delta Q = \Delta U + \Delta W$ .....**(01)**

Adiabatic process $\Delta Q = 0 \Rightarrow -\Delta U = \Delta W$ .....**(01)**

$-\Delta U = \Delta W = -nRT_R\left(1-\frac{P_0}{P}\right)$ (work done on the system)

Given $\Delta U = nC_V\,\Delta T$, $C_V = 5R/2$

$\Rightarrow \Delta T = \frac{\Delta U}{nC_V}$ .....**(01)**

$= \frac{\left(nRT_R\left(1-\frac{P_0}{P}\right)\right)}{n\ 5/2\ R}$

$= \frac{2}{5}\left(1-\frac{P_0}{P}\right)T_R$ .....**(No marks allocated)**

(iv) Pressure rises to $\frac{nR}{V}(T_R + \Delta T)$ .....**(01)**

$= \frac{nRT_R}{V} + \frac{nR\Delta T}{V} = P + P\left[\frac{2}{5}\left(1-\frac{P_0}{P}\right)\right]$ .....**(01)**

Change in pressure $\Delta P = \frac{2}{5}(P - P_0)$

Alternative Method

$\frac{\Delta P}{\Delta T} = \frac{P}{T_R}$ .....**(01)**

$\Delta P = \frac{P}{T_R} \times \frac{2}{5}\left(1-\frac{P_0}{P}\right)T_R$ .....**(01)**

Change in pressure $\Delta P = \frac{2}{5}(P - P_0)$

(c) (i) $1\ \text{psi} = 7\ \text{kPa}$

$P_0 = (20 \times 7 + 100) = 240\ \text{kPa}$ .....**(01)**

$P = (30 \times 7 + 100) = 310\ \text{kPa}$ .....**(01)**

$\Delta T = \frac{2}{5}\left(1-\frac{p_0}{p}\right)T_R = \frac{2}{5}\left(1-\frac{240}{310}\right) \times 300$ .....**(01)**

ΔT = 27 K OR 27 ^{0}C [27.0 – 27.1] .....**(01)**

(ii) $\Delta P = \frac{2}{5}(310 - 240)$ .....**(01)**

$= 28\ \text{kPa}$ **OR** 4 psi

Maximum pressure in the tyre due to change in pressure,

$P_{max} = (310 + 28)$ **OR** $(30 + 4)$ .....**(01)**

$= 338\ \text{kPa}$ **OR** $= 34$ psi .....**(01)**

(iii) 1. Usual pumping process is not adiabatic. .....**(01)**

2. Normal air cannot be considered as an ideal gas. .....**(01)**

Part (B)

Read the following passage and answer the questions.

Radioactivity is a spontaneous decay process by which an unstable nucleus becomes a stable nucleus by emitting radiation. Decay rate is directly proportional to the number of radioactive atoms present at that instant but independent of external physical conditions.

Radioactive iodine ^{131}I is used in nuclear medicine to treat patients with thyroid cancer. The half-life time of ^{131}I is 8 days. It decays to stable ^{131}Xe initially by emitting a β^- particle and then by emitting a γ-photon. The maximum tissue penetration length of this β^- is 2 mm. Usually ^{131}I is administered to patients as sodium iodide ($Na^{131}I$) in the form of a capsule. Once administered, it is absorbed into the blood stream and concentrated in the thyroid gland. Radiation emitted from ^{131}I kills most of the cancer cells in the thyroid gland.

Since the patient becomes a potential source of radiation, precautions must be taken to minimize the radiation exposure to others around. The amount of radiation emitted by the patient is proportional to the activity of the dose administered. In medical practice, the common unit used for activity is Curie (Ci) which is not an SI unit. One Curie is equal to 37×10^9 disintegrations per second.

A radioactive material inside the body, diminishes not only by radioactive decay but also by biological clearance. This clearance is purely a biological process and follows an exponential variation, characterized by the decay constant λ_b. Hence the effective decay constant λ_e, due to both radioactive decay and biological clearance can be stated as $\lambda_e = \lambda_p + \lambda_b$, where λ_p is the decay constant corresponding to physical radioactive decay. The effective half-life time, which is used for radiation protection measures, is calculated from the effective decay constant.

(*a*) (i) State **two** differences between the emissions of β^- and γ.

(ii) Rewrite the following decay equation replacing a, b, and c with correct numbers.

$$^{131}_{53}I \longrightarrow {}^{131}_{a}Xe + {}^{b}_{c}\beta^-$$

(*b*) A fresh sample of $Na^{131}I$, having an activity of 100 mCi is received by a hospital. The sample is stored in a lead container at room temperature.

(i) What is the SI unit used for activity?

(ii) Write down an expression for the decay constant λ in terms of half-life time T.

(iii) Calculate the activity of the above sample after 4 days and express the answer in SI units. (Take ln 2 = 0·7 and $e^{-0.35} = 0.7$)

(iv) Hence, express the change in activity as a percentage.

(v) Is it possible to reduce the activity of the $Na^{131}I$ sample if it is stored at 0 °C instead of storing at room temperature? Explain the answer.

(*c*) A small amount of $Na^{131}I$ sample having an activity of 100 mCi is administered to a thyroid patient.

(i) When dealing with such a patient, for which mode of emission, the radiation protection measures should be taken? Explain the answer.

(ii) Show that the effective half-life time T_e of ^{131}I in thyroid gland can be given by $\frac{1}{T_e} = \frac{1}{T_p} + \frac{1}{T_b}$, where T_p and T_b are the half-life times due to radioactive decay and biological clearance, respectively.

(iii) If the biological half-life time of ^{131}I in thyroid gland is 24 days, calculate the effective half-life time of ^{131}I (in days).

(iv) Calculate the percentage change in the activity after 4 days of administration of ^{131}I. (Take $e^{-0.46} = 0.63$)

(v) According to radiation protection regulations, ^{131}I treated patients can be discharged from the hospital when the activity is below or equal to 50 mCi. If this regulation is followed, how long the above ^{131}I treated patient has to be kept in isolation in the hospital before discharging?

10. Part (B)

(a) **(i)**

β^-	γ
is a particle emission	is a photon/ an electromagnetic radiation.
β^- emission changes the proton number/ atomic number)	no change in proton number/ atomic number

(02 Marks for each difference).....**(04)**

(No Marks for properties of β^- and γ)

(ii) $^{131}_{53}\mathrm{I} \rightarrow {}^{131}_{54}Xe + {}^{0}_{-1}\beta^-$

$a = 54, \quad b = 0,$ and $c = -1$ **(01× 3)**.....**(03)**

(b) **(i)** Bq (Becquerel) .....**(02)**

(ii) $\lambda = \frac{\ln 2}{T}$ **OR** $\lambda = \frac{0.693}{T}$ **OR** $\lambda = \frac{0.7}{T}$ .....**(02)**

(iii) $A_4 = A_0 e^{-\lambda t}$

$= 100 \times e^{-\frac{0.693}{8}\times 4} = 100 \times e^{-0.35}$

$= 70$ mCi

$= 70 \times 37 \times 10^6$ Bq

$= 2.59 \times 10^9$ Bq .....**(No marks allocated)**

(iv) Change $= \frac{(100-70)\text{mCi}}{100\text{ mCi}} \times 100\%$

$= 30\ \%$ .....**(No marks allocated)**

(v) No .....**(02)**

Radioactivity is independent of external physical conditions. .....**(02)**

(c) **(i)** γ radiation .....**(02)**

<u>β^- will not come out of the body</u> as the <u>maximum penetration length is 2 mm.</u>

OR

<u>γ radiation has longer penetration length/Power</u> .....**(02)**

(ii) $\lambda_e = \lambda_p + \lambda_b$

Since $\lambda = \frac{0.693}{T}$

$\frac{0.693}{T_e} = \frac{0.693}{T_p} + \frac{0.693}{T_b}$ .....**(03)**

Therefore, $\frac{1}{T_e} = \frac{1}{T_p} + \frac{1}{T_b}$

(iii) $\frac{1}{T_e} = \frac{1}{8} + \frac{1}{24}$ .....**(02)**

$T_e = 6$ days .....**(02)**

(iv) $A_4 = A_0 e^{-\lambda t}$

$= 100 \times e^{-\frac{0.693}{6}\times 4} = 100 \times e^{-0.46}$

$= 63$ mCi

Change $= \frac{(100-63)}{100} \times 100\%$

$= 37\ \%$ .....**(No marks allocated)**

(iv) 6 days .....**(04)**

Because the effective half lifetime is 6 days.